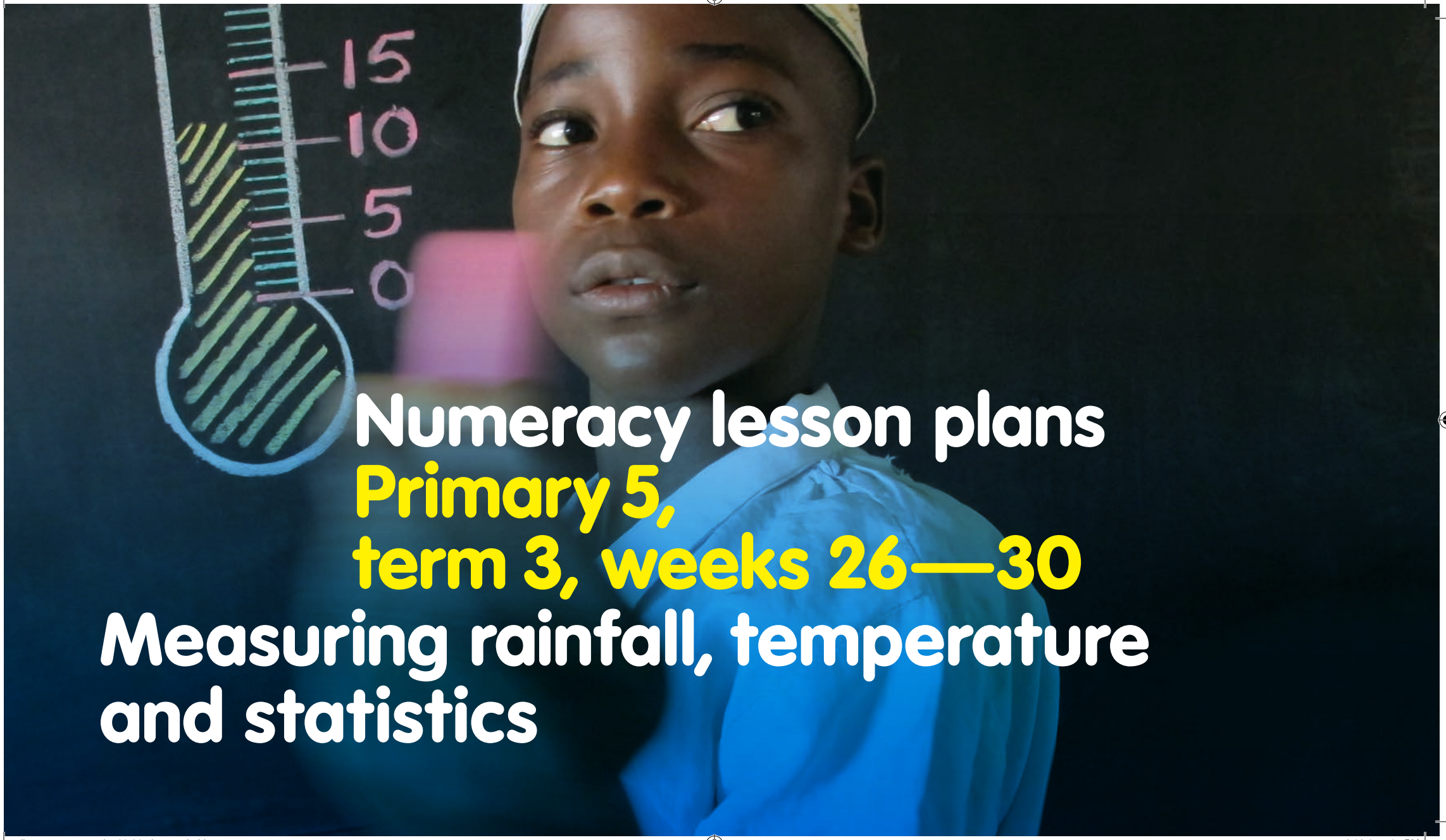

Numeracy lesson plans
Primary 5, term 3, weeks 26—30
Measuring rainfall, temperature and statistics

jigawa-5-num-weeks-26-30-closeout.indd 1 11/10/16 1:07 PM

Numeracy lesson plans
Primary 5,
term 3, weeks 26—30
Measuring rainfall, temperature and statistics

jigawa-5-num-weeks-26-30-closeout.indd 2 11/10/16 1:07 PM

Introduction

It is pertinent to say that teacher training remains the key element in improving schools and increasing learning outcomes.

Jigawa State Ministry of Education Science and Technology (MOEST) and the State Universal Basic Education Board (SUBEB) are working with the United Kingdom (UK) Department for International Development (DFID) and Education Sector Support Programme in Nigeria (ESSPIN), to increase capacity of teachers and head teachers to be effective and accountable on literacy, numeracy and leadership in Primary schools.

This work has focussed on how to make teaching child centred, and the organisational structure needed to improve service delivery. With the introduction of the full lesson plans, which came after the initial pilot abridged version, the story of ineffective methods of teaching literacy and numeracy is changing.

The introduction of lesson plans was to ensure that classroom teachers' capacity was improved.

Among other things, the lesson plans sought to address the issue of poor methods of teaching by offering step-by-step guidance to teachers on how to deliver good quality lessons in literacy and numeracy.

The complete modules of lesson plans for Primary 1—5 were produced through the efforts of the State School Improvement Team (SSIT), with technical assistance from ESSPIN funded by the UK Department for International Development (DFID).

Alongside the plans the new structure and process ensures that teachers are continuously supported by both the SSITs and the Local Government Education Authority (LGEA) based School Support Officers (SSOs).

I am confident that with the correct implementation and targetted support, these lesson plans will raise standards and improve the quality of teaching and learning outcomes.

Salisu Zakar Hadejia
Executive Chairman,
SUBEB, Jigawa State

The numeracy lessons teach calculation, shape, symmetry, fractions and time. Each week focuses on one of these topics.

How?

How

This section illustrates a key concept through simple instructions and photographs. A sign at the top of the column shows you which part of the lesson uses this resource.

Learning expectations

Every pupil in the class will be at a different stage of understanding in maths. The first page of each week outlines learning expectations for the week. These learning expectations are broken into three levels:

What **all** pupils will be able to do.

What **most** pupils will be able to do.

What **some** pupils will be able to do.

Assessment

On each weekly page there is an assessment task for you to carry out with five pupils at the end of the week. This will help you find out whether they have met the learning expectations.

Next to the task, there is an example of a pupil's work, which shows what a pupil can do if they have met the learning expectations.

If most pupils have not met the learning expectations, you may have to teach some of the week again.

jigawa-5-num-weeks-26-30-closeout.indd 4 11/10/16 1:07 PM

Daily practice

Helps the pupils to practise something they have previously learned. It should only last 15 minutes and move at a fairly fast pace.

Introduction

Provides the focus for the lesson. Often involves a variety of fun, quick activities which prepare the pupils for the main topic.

Main activity

Gives the pupils the opportunity to explore the main topic in different ways. This usually involves group, pair or individual tasks. Your role as a teacher during the main activity is to work with groups and individuals to help them understand the ideas.

Plenary

Finishes the lesson with different ways of reviewing learning.

Grade/
Type of lesson plan

Lesson
title

Weekly page

Primary 5, numeracy lesson plans

Week 26:

Fractions

Words/phrases

Write these words on the chalkboard and leave them there for the week.

fraction
equivalent
multiplication
division
mixed fraction
improper fraction
numerator
denominator
common denominator
mixed numbers
unlike fractions

Learning expectations

By the end of the week:

All pupils will be able to:
Identify equivalent fractions.

Most pupils will be able to:
Change improper fractions to mixed numbers.

Some pupils will be able to:
Add and subtract unlike fractions.

Assessment task

Instructions:

Ask an individual pupil to:

1
Find three equivalent fractions for the following:

$\frac{1}{3}$

$\frac{1}{5}$

2
Calculate the following fractions:

$\frac{3}{8} + \frac{2}{4} =$

$\frac{6}{9} - \frac{1}{3} =$

$\frac{3}{6} + \frac{8}{12} =$

$\frac{7}{8} + \frac{15}{32} =$

Example of a pupil's work

This pupil can:

Find equivalent fractions.

Add and subtract unlike fractions.

Solve improper fractions.

1 $\frac{1}{3} = \frac{2}{6} = \frac{4}{12}$

$\frac{1}{5} = \frac{2}{10} = \frac{10}{50}$

2 $\frac{3}{8} + \frac{2}{4} = \frac{3}{8} + \frac{4}{8} = \frac{7}{8}$

$\frac{6}{9} - \frac{1}{3} = \frac{6}{9} - \frac{3}{9} = \frac{3}{9}$

$\frac{3}{6} + \frac{8}{12} = \frac{3}{6} + \frac{4}{6} = \frac{7}{6} = 1\frac{1}{6}$

$\frac{7}{8} + \frac{15}{36} = \frac{28}{36} + \frac{15}{36} = \frac{43}{36} = 1\frac{7}{36}$

Lesson title

Week 26: Fractions

Day 1: Equivalent fractions

Paper strips

Learning outcomes

By the end of the lesson, most pupils will be able to:

Quickly recall the 4 and 8 times tables.

Identify equivalent fractions.

Preparation

Before the lesson:

Read How? Fraction strips, as shown below, and cut six paper strips (the same size) for each group.

How? Fraction strips

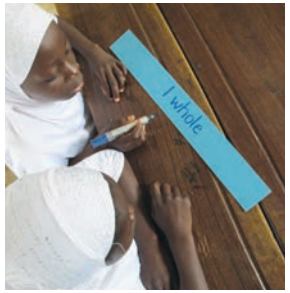

Tell the groups to write '1 whole' on one of the strips of paper.

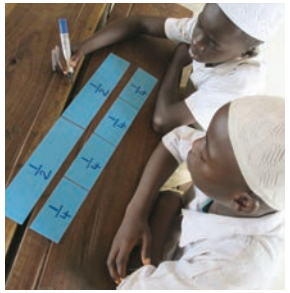

Fold and label the second strip into halves and the third strip into quarters.

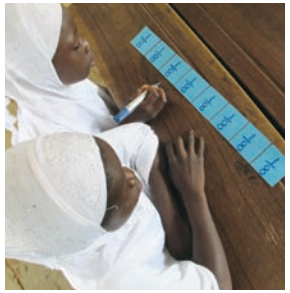

Fold and label the next strip into eight equal parts (eighths).

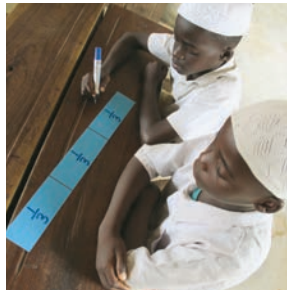

Fold and label the next strip into three equal parts (thirds).

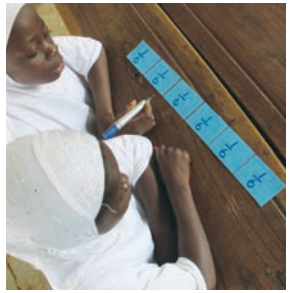

Fold and label the final strip into six equal parts (sixths).

15 minutes	10 minutes	How	Paper strips	25 minutes	Fraction strips	10 minutes	Fraction strips

Daily practice

Group task

Choose different groups to recite the 2, 4 and 8 times tables.

Ask the groups to write the 4 and 8 times tables in their exercise books.

Ask them to say what they notice about the answers, eg: the 8 times table answers are double the 4 times table answers.

Ask each group to say the 8 times table back-wards and ask the other groups if they are correct.

Introduction

Whole class teaching

Remind the groups that a fraction is a part of a whole.

Ask each group to say some fractions they have learned, eg: half, quarter, eighth.

Teach How? Fraction strips, as shown left, using the paper strips.

Main activity

Group task

Explain that equivalent fractions have the same value, even though they may look different.

Tell the groups to line up the fraction strips underneath each other on their desks.

Write on the chalkboard:

$\frac{1}{2} =$

Ask the pupils to find equivalent fractions, eg:

$\frac{1}{2} = \frac{2}{4} = \frac{3}{6} = \frac{4}{8}$

Repeat with other examples.

Remind the groups that:
= means 'the same as',
> means 'greater than'
and < means 'less than'.

Say, 'three quarters is greater than a half' and write on the chalkboard:

$\frac{3}{4} > \frac{1}{2}$

Write other examples on the chalkboard, eg:

$\frac{2}{8} \square \frac{1}{2}$

Tell the groups to use the fraction strips to help write the correct sign between each pair of fractions in their exercise books.

Plenary

Individual task

Ask the pupils to draw two rectangles, the same size, in their exercise books.

Tell them to divide the first rectangle into thirds and shade in 2 thirds.

Tell the pupils to divide the next rectangle into sixths and shade in the equivalent fraction.

Ask the pupils:

'What is the equivalent fraction?'

'How do you know?'

Keep the fractions strips carefully for the next day.

Lesson title

Week 26: Fractions

Day 2: Making equivalent fractions

Grid/ Fraction strips

Learning outcomes

By the end of the lesson, most pupils will be able to:

Complete a multiplication grid for the 2, 4 and 8 times tables.

Make equivalent fractions.

Preparation

Before the lesson:

Copy the multiplication grid from today's daily practice on to the chalkboard.

Have ready the fraction strips from Week 26, Day 1 (yesterday).

Read How? Equivalent fractions, as shown below.

How? Equivalent fractions

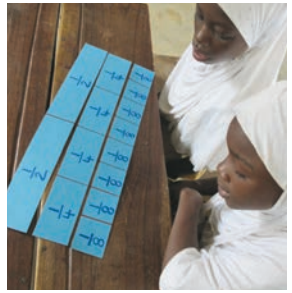

Tell the groups to find fractions equivalent to a half using the fraction strips.

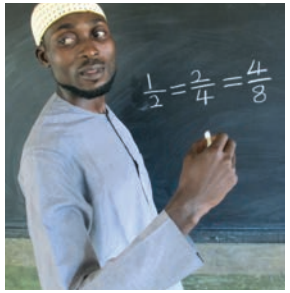

Ask, 'What has happened to the numerator and denominator?'

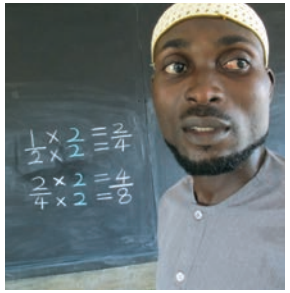

Explain that the numerator and the denominator have been multiplied by two.

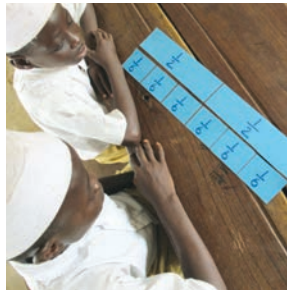

Tell the groups to find a fraction equivalent to three sixths using the fraction strips.

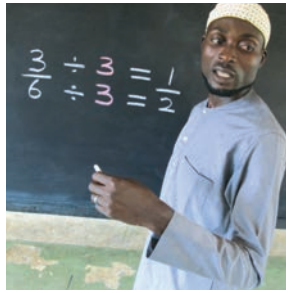

Explain that the numerator and the denominator have been divided by three.

15 minutes | Grid

10 minutes

25 minutes | How

10 minutes | Fraction strips

Daily practice

Group task

Ask the groups to copy the multiplication grid carefully in their exercise books.

Explain that they need to multiply the top row numbers by 2 to fill in the squares on the second row.

To fill in the squares on the third row they need to multiply the numbers on the top row by 4.

For the fourth row they need to multiply the top row numbers by 8.

Multiplication grid

×	4	7	9	8	5
2		14			
4					
8				64	

Introduction

Pair task

Remind the pupils that the top number of a fraction is the 'numerator' and the bottom number is the 'denominator'.

Write some examples of fractions on the chalkboard.

Choose some pairs to say the fractions and point to the numerator and the denominator.

Explain that we can write 1 as a fraction:

$$1 = \frac{2}{2} = \frac{3}{3} = \frac{4}{4} = \frac{5}{5}$$

Choose some groups to read the fractions, eg: 'Two halves, three thirds.'

Main activity

Group task

Teach How? Equivalent fractions, as shown left.

Explain that we divide to make larger fractions and we multiply to make smaller fractions.

Explain that the fraction has the same value even though the numerator and the denominator have changed.

Ask the groups to say equivalent fractions of a half by multiplying the numerator and the denominator by the same whole number and write them on the chalkboard, eg:

$$\frac{2}{4}\ \frac{(x2)}{(x2)} = \frac{4}{8} = \frac{5}{10} = \frac{6}{12}$$

Write some fractions on the chalkboard and ask the groups to write an equivalent fraction for each one in their exercise books:

$$\frac{3}{4}$$

$$\frac{2}{3}$$

Plenary

Group task

Ask the groups to use the fraction strips to find the equivalent fraction for six eighths.

Remind the class that we can also divide to find equivalent fractions and write on the chalkboard:

$$\frac{6}{8} \div \frac{2}{2} = \frac{3}{4}$$

Lesson
title

Week 26: Fractions

Day 3: Common denominator

Learning outcomes

By the end of the lesson, most pupils will be able to:

Quickly recall the 3 and 6 times tables.

Find the common denominator to add unlike fractions.

Preparation

Before the lesson:

Read How? Common denominator, as shown below.

How? Common denominator

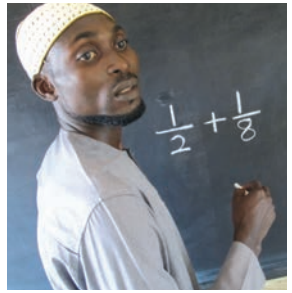

On the chalkboard, demonstrate adding two fractions.

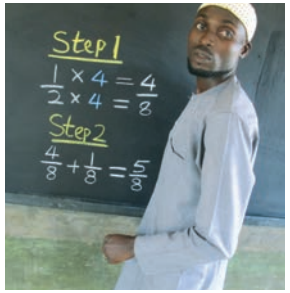

Demonstrate making them have the same denominator. Add them up.

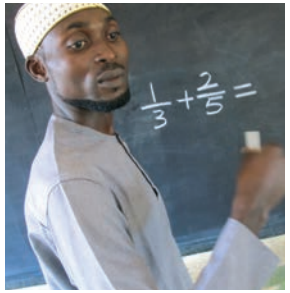

Explain that sometimes we have to change both denominators.

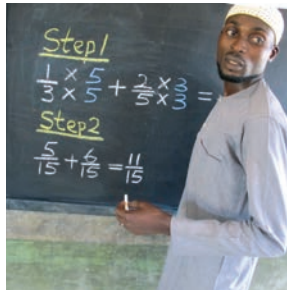

Multiply the top and the bottom of each fraction by the denominator of the other.

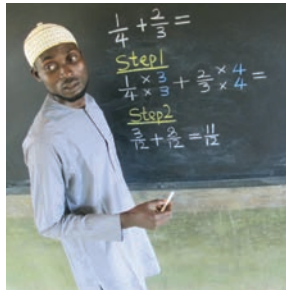

Repeat with other fractions.

15 minutes	10 minutes	25 minutes	How	10 minutes
Daily practice	**Introduction**	**Main activity**		**Plenary**

Group task

Choose different groups to recite the 3 and 6 times tables.

Ask the groups to write the 3 and 6 times tables in their exercise books.

Ask them to say what they notice about the answers, eg: the 6 times table answers are double the 3 times table answers.

Ask each group to say the 6 times table backwards and ask the other groups if they are correct.

Pair task

Remind the class that we often need to change fractions into equivalent fractions when we are doing calculations.

Demonstrate dividing to make an equivalent fraction:

$$\frac{6 \div 6}{12 \div 6} = \frac{1}{2}$$

Choose some pupils to help you demonstrate multiplying to make an equivalent fraction:

$$\frac{3 \times 3}{5 \times 3} = \frac{9}{15}$$

Remind the class that we divide to make larger fractions and multiply to make smaller fractions.

Whole class teaching

Explain to the pupils: 'Fractions need to have the same denominator when we are doing calculations. This is called the "common denominator".'

Teach How? Common denominator, as shown left.

Group task

Write these calculations on the chalkboard:

$$\frac{2}{3} + \frac{4}{5} =$$

$$\frac{1}{2} + \frac{3}{7} =$$

Ask the groups to complete the calculations in their exercise books.

Whole class teaching

Ask some groups to explain how they worked out the calculations on the chalkboard.

Lesson title

Week 26: Fractions

Day 4: Adding and subtracting fractions

Learning outcomes

By the end of the lesson, most pupils will be able to:

Quickly recall the 9 times table.

Add and subtract unlike fractions.

Preparation

Before the lesson:

Read How? Adding and subtracting fractions, as shown below.

How? Adding and subtracting fractions

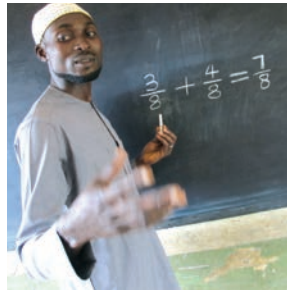

Explain that we can add and subtract the numerators when the denominator is the same.

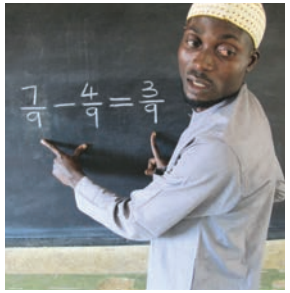

The denominator stays the same.

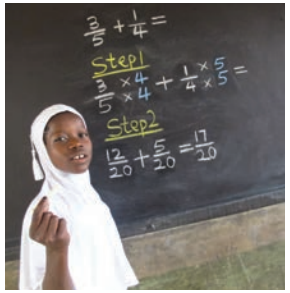

Remind the pupils how to find the common denominator.

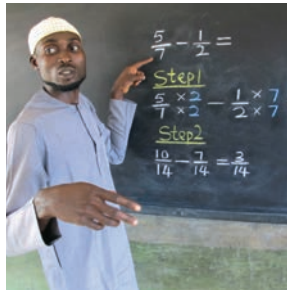

Explain that we need to do this when the denominators are different.

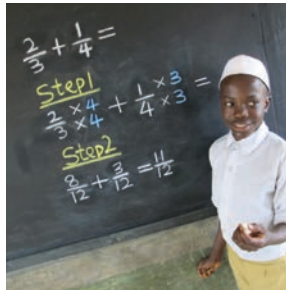

Repeat with another example.

15 minutes	10 minutes	25 minutes How		10 minutes
Daily practice	**Introduction**	**Main activity**		**Plenary**
Whole class teaching	**Group task**	**Whole class teaching**	**Pair task**	**Whole class teaching**
Choose some pupils to help you write the 9 times table on the chalkboard. Explain this quick method to work out the answers in the 9 times table: 2 x 9 = 2 – 1 = 1 9 – 1 = 8 18 3 x 9 = 3 – 1 = 2 9 – 2 = 7 27 Ask the pupils to write the 9 times table backwards in their exercise books.	Write the following fractions on the chalkboard and ask the groups to find as many equivalent fractions as they can for each one: $\frac{3}{4}$ $\frac{2}{5}$ $\frac{4}{6}$ Remind the groups that they can multiply or divide the numerator and denominator by the same number to find equivalent fractions.	Teach How? Adding and subtracting fractions, as shown left.	Write the following calculations on the chalkboard and ask the pairs to complete them in their exercise books: $\frac{8}{9} - \frac{1}{2} =$ $\frac{1}{5} - \frac{3}{6} =$ $\frac{9}{10} - \frac{1}{3} =$	Draw five circles on the chalkboard and divide each one into 8 equal parts. Choose some pairs to shade the following fractions of the circles: $\frac{1}{4}$ $\frac{3}{8}$ $\frac{1}{2}$ $\frac{1}{8}$ $\frac{3}{4}$ Ask the pupils to say the fractions, from the biggest to the smallest.

Lesson title

Week 26: Fractions

Day 5: Improper fractions

Flash cards

Learning outcomes

By the end of the lesson, most pupils will be able to:

Use times tables to calculate division sums.

Change improper fractions into mixed number fractions.

Preparation

Before the lesson:

Read How? Improper fractions and make a set of eight flash cards showing one quarter, as shown below.

How? Improper fractions

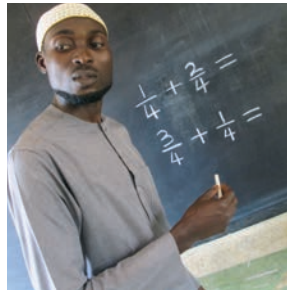

Ask each group to use the cards to complete the sums on the chalkboard.

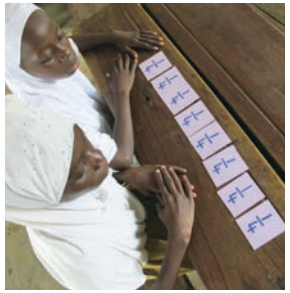

Choose a group to add seven cards and write the fraction on the chalkboard.

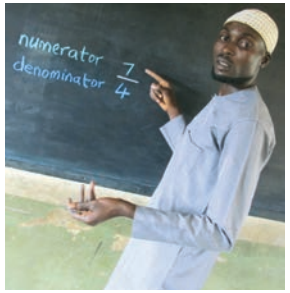

This is an improper fraction as the numerator is greater than the denominator.

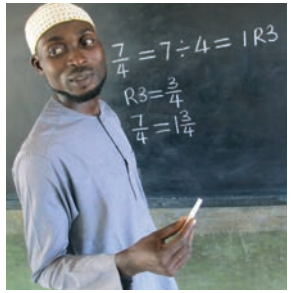

To make a mixed number, we need to divide the numerator by the denominator.

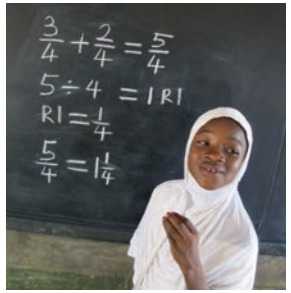

Ask the groups to add three quarters and two quarters.

15 minutes

Daily practice

Group task

Choose some pupils to write the 7 times table on the chalkboard.

Write '56 ÷ 7 =' and ask the pupils which times table will give them the answer, ie:
8 x 7 = 56

Ask, 'If I know that 9 x 7 = 63, what other times and division sums do I know?', ie:
7 x 9 = 63
63 ÷ 7 = 9
63 ÷ 9 = 7

Write:
21 ÷ 7 =
49 ÷ 7 =

Ask the pupils to complete these sums in their exercise books.

15 minutes

How

Introduction

Group task

Write these fractions on the chalkboard:

$\frac{6}{3}$ $\frac{10}{7}$ $\frac{6}{4}$ $\frac{9}{10}$ $\frac{9}{6}$

Ask some pupils to read them and point to the numerators and the denominators.

Explain that these are called 'improper fractions' because the numerator is greater than the denominator.

Teach How? Improper fractions, as shown left.

20 minutes

Main activity

Pair task

Write these improper fractions on the chalkboard:

$\frac{5}{2}$ $\frac{23}{3}$ $\frac{34}{4}$ $\frac{45}{7}$

Ask the pairs to write them as mixed fractions in their exercise books.

Choose some pairs to explain their answers on the chalkboard.

Individual task

Demonstrate adding fractions and changing improper fractions on the chalkboard, eg:

$\frac{5}{8} + \frac{6}{8} = \frac{11}{8}$

Answer = $1\frac{3}{8}$

Write the following on the chalkboard and ask the pupils to complete this sum in their exercise books:

$\frac{6}{9} + \frac{5}{9} =$

10 minutes

Plenary

Whole class teaching

Write on the chalkboard:

$\frac{3}{5} + \frac{5}{6} =$

Choose some pupils to help you solve it.

Grade/
Type of lesson plan

Weekly page

Primary 5, numeracy lesson plans

Lesson
title

Week 27:

Fractions and decimals

Words/phrases

Write these words on the chalkboard and leave them there for the week.

rounding
estimate
equivalent fractions
decimal fractions
tenths
hundredths
percentage

Learning expectations

By the end of the week:

All pupils will be able to:
Change tenths to decimal fractions.

Most pupils will be able to:
Convert a fraction to a percentage.

Some pupils will be able to:
Solve word problems involving percentages.

Assessment task

Instructions:

Ask individual pupils to complete these tasks in their exercise books.

1
Change these tenths into decimal fractions:
0.10
0.45

2
Convert these fractions to percentages:

$\frac{3}{4}$

$\frac{2}{4}$

3
Solve the following word problem:
A market seller has 80 cows. He sells 40% of the cows. How many cows are left?

Example of a pupil's work

This pupil can:

Change tenths into decimal fractions.

Convert fractions into percentages.

Solve a word problem involving percentages.

1 $0.10 = \frac{1}{10}$

$0.45 = \frac{45}{100} = \frac{9}{20}$

2 $\frac{3}{4} = 0.75$

$\frac{2}{4} = 0.50$

3 80 cows = 100%

1% = 0.8

40% = 40 × 0.8 = 32

80 − 32 = 48

There are 48 cows left.

Lesson title

Hundred square/ Table/Word problems

Week 27: Fractions and decimals

Day 1: Fraction problems

Learning outcomes

By the end of the lesson, most pupils will be able to:

Round whole numbers to the nearest Ten and the nearest Hundred.

Solve problems involving fractions.

Preparation

Before the lesson:

Read How? Rounding and draw a Hundred square and a rounding table, as shown below, on the chalkboard.

Copy the word problems in today's main activity on to the chalkboard.

How? Rounding

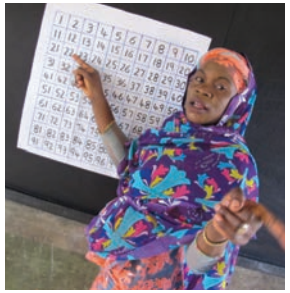

Ask some pupils to round numbers on the Hundred square to the nearest Ten.

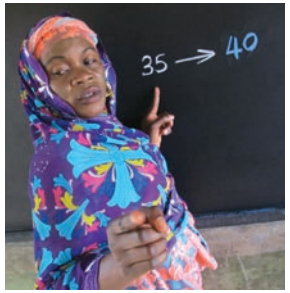

Remind the class that numbers ending in 5 are rounded up to the next Ten.

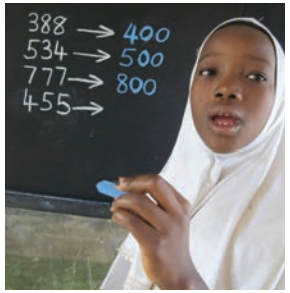

Remind the class how to round numbers to the nearest Hundred.

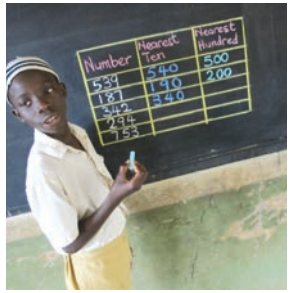

Ask the pupils to help you to complete the rounding table.

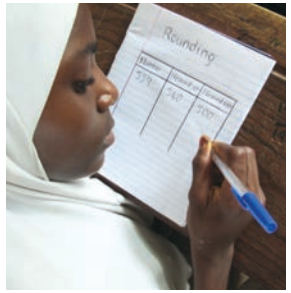

Ask the pupils to copy and complete the rounding table in their exercise books.

15 minutes **How**

15 minutes

20 minutes Word problems

10 minutes

Daily practice

Whole class teaching

Teach How? Rounding, as shown left.

Introduction

Whole class teaching

Write on the chalkboard:

$\frac{1}{5}$ of 40 =

Ask the class the following question: 'What number will I have to divide by to find a fifth?'

Revise the link with division, eg: 40 ÷ 5 = 8

Write on the chalkboard:

$\frac{2}{3}$ of 30 =

Explain how to find one third of 30 and multiply the answer by 2.

Main activity

Whole class teaching

Read these word problems on the chalkboard:

'Fatima has 40 apples. She gives a quarter to her sister and one half to her father. She sells the remaining apples. How many apples does her sister get? How many does her father get? How many does Fatima sell?'

'There are 60 melons on a plant. Two thirds are ripe. How many are unripe?'

Ask the groups to discuss the calculations needed to solve the problems.

Group task

Ask the groups to solve the problems in their exercise books.

Tell them to use the quickest methods they can find, ie: for the last problem if two thirds are ripe, then one third must be unripe so they just need to divide 60 by 3.

Plenary

Whole class teaching

Invite some pupils to the chalkboard to explain how they worked out their answers.

Lesson title

Week 27: Fractions and decimals

Day 2: Tenths

Number lines/ Paper strips

Learning outcomes

By the end of the lesson, most pupils will be able to:

Round numbers to estimate answers.

Relate fractions to single-place decimals.

Preparation

Before the lesson:

Read How? Decimal fractions and draw number lines divided into tenths on the chalkboard, as shown below.

Cut a strip of paper, measuring 30cm x 5cm, for each pair.

How? Decimal fractions

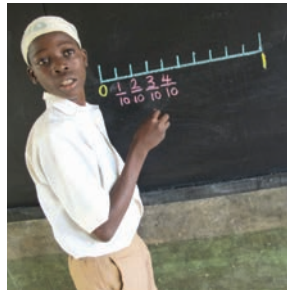

Ask some pupils to write the tenths on the number line, from 0—1.

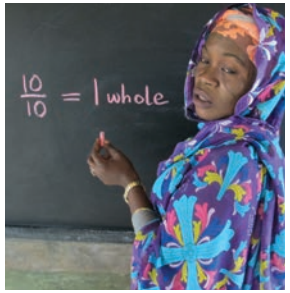

Explain that 10 tenths is the same as a whole.

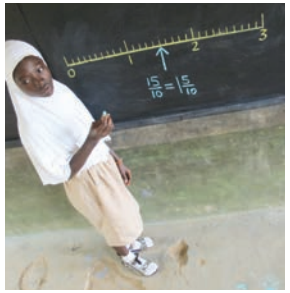

Ask the pupils to say other divisions as improper fractions and mixed numbers.

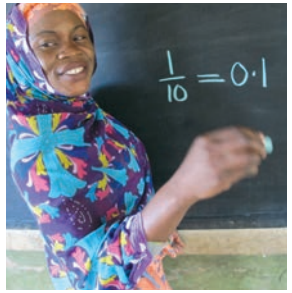

Remind the class that a tenth can also be written as a decimal fraction, eg: 0.1

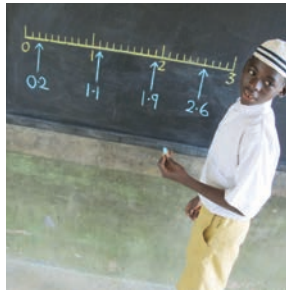

Ask the pairs to write some decimal fractions on the number line.

15 minutes	10 minutes	How	25 minutes	Paper strips	10 minutes	Decimal strips

Daily practice

Pair task

Explain that rounding can help us to estimate the answer to a calculation.

Write on the chalkboard: '377 + 98 ='.

Round the numbers to the nearest Ten: 380 + 100.

Explain that this gives us an estimate of 480.

Ask the pairs to round the numbers in these calculations and say their estimates:
27 + 3 =
179 + 97 =
39 – 13 =
631 – 205 =

Introduction

Whole class teaching

Choose some pupils to write these fractions on the chalkboard:
three tenths
eight tenths
five tenths

Teach How? Decimal fractions, as shown left.

Remind the class that the decimal point separates the whole number and the fraction number.

The first number before the point is the Unit and the number after the point is the tenth.

Main activity

Whole class teaching

Give each pair a strip of paper.

Explain they are going to make a decimal strip.

Tell the pairs to divide the strip into 10 sections, 3cm apart.

Label each section with the fraction:

$\frac{1}{10}$ $\frac{2}{10}$ $\frac{3}{10}$ up to $\frac{10}{10}$

One the other side, label each section with the decimal fraction:
0.1
0.2
0.3
up to 1.0

Pair task

Explain that some decimal fractions can be changed into equivalent fractions.

Write on the chalkboard:

$0.6 = \frac{6}{10}$

$\frac{6}{10} \div \frac{2}{2} = \frac{3}{5}$

Write the following on the chalkboard:
0.8
0.4
0.9
0.5
0.7
0.2

Ask the pairs to write the decimals in their exercise books and write them as fractions and any equivalent fractions.

Plenary

Whole class teaching

Tell the pairs to take their decimal strips outside.

Call out a number with decimals or fractions, eg: 3.6 or $3\frac{6}{10}$

Tell the pairs to find other pairs to make that number with their decimal strips.

Lesson title

Week 27: Fractions and decimals

Day 3: Hundredths

Table/ Hundred square

Learning outcomes

By the end of the lesson, most pupils will be able to:

Round numbers to one decimal place.

Relate fractions to two-place decimals.

Preparation

Before the lesson:

Copy the rounding table, shown in today's daily practice, on to the chalkboard.

Read How? Hundredths and have ready a blank Hundred square, as shown below.

How? Hundredths

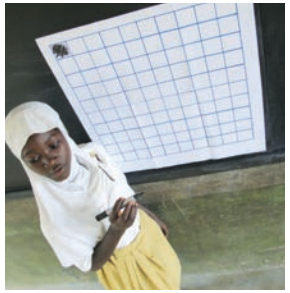

Shade in one square on the Hundred square and ask a pupil to write the fraction.

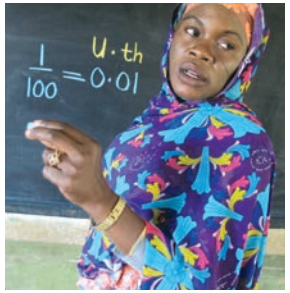

Remind the class that one hundredth is 0.01 as a decimal fraction.

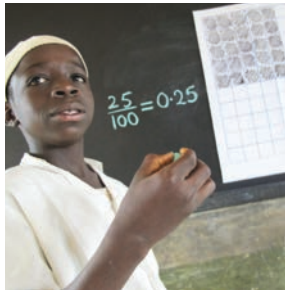

Shade in 10 squares and write the fraction and the decimal fraction.

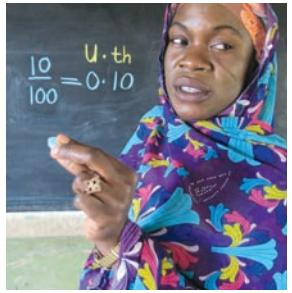

Choose pupils to shade in more squares and write the fraction and decimal fraction.

15 minutes | Table

15 minutes

20 minutes | How

Hundred square

10 minutes

Daily practice

Pair task

Remind the pairs that they have been rounding numbers.

Explain that we can also round decimal numbers to the nearest tenth.

Write on the chalkboard:
'62.63 rounds to 62.60'
'578.87 rounds to 578.90'

Ask the pairs to complete the rounding table in their exercise books.

Rounding table

	Round to nearest tenth
67.44	
34.67	
24.19	
654.14	

Introduction

Whole class teaching

Say, 'three tenths', 'eight tenths', 'five tenths' and choose some pupils to write these fractions on the chalkboard.

Ask some pupils to write the decimal fraction underneath each fraction.

Main activity

Whole class teaching

Teach How? Hundredths as shown left.

Write the following decimal fractions on the chalkboard:
0.78
2.35
1.23
0.60
0.73

Ask the pupils to say them with you.

Make sure that they read the numbers correctly, eg: 0.78 is 'zero point seven eight', not zero point seventy eight.

Ask the pupils to write the fractions next to each decimal, eg:
$2.35 = 2\frac{35}{100}$

Pair task

Say some decimal fractions and ask the pairs to point to their position on the blank Hundred square.

Remind the class of the meaning of > and <.

Write the following sets of decimal fractions on the chalkboard and tell the pairs to write the correct symbol between them in their exercise books:

0.46 ☐ 0.56
0.9 ☐ 0.09
5.5 ☐ 0.55
0.89 ☐ 0.9

Plenary

Pair task

Ask the pairs to help you write equivalent fractions and decimal fractions for one quarter on the chalkboard, ie:

$\frac{25}{100} = \frac{1}{4} = 0.25$

Write the following fractions on the chalkboard:

$\frac{50}{100}$

$\frac{25}{100}$

$\frac{40}{100}$

Ask the pairs to discuss different ways to write each fraction.

Lesson title

Week 27: Fractions and decimals

Day 4: Fractions and percentages

Hundred square

Learning outcomes

By the end of the lesson, most pupils will be able to:

Round numbers to two decimal places.

Convert a fraction into a percentage.

Preparation

Before the lesson:

Have ready a blank Hundred square and read How? Percentages, as shown below.

How? Percentages

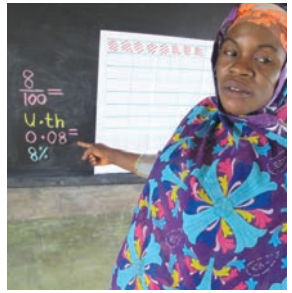

Shade eight squares of the Hundred square and explain that eight out of a Hundred is 8%.

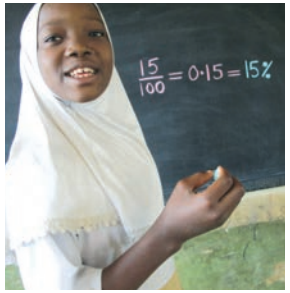

Shade 15 squares and ask, 'What percentage is shaded?'

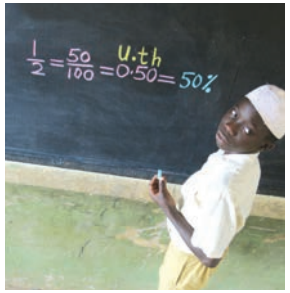

Cover half of the squares and ask, 'What percentage is shaded?'

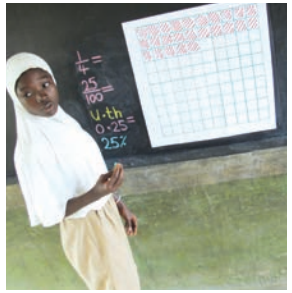

Cover a quarter of the squares and ask, 'What percentage is shaded?'

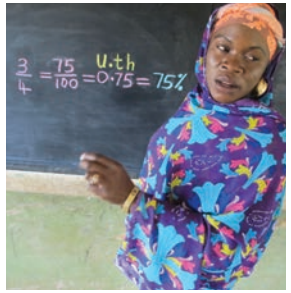

Cover three quarters of the squares and ask, 'What percentage is shaded?'

15 minutes

Daily practice

Whole class teaching

Write the following decimal numbers on the chalkboard and ask the pupils to round them to the nearest tenth:
1.72
3.26
3.44
1.22
5.08

Explain that we can also round decimal numbers to the nearest whole number.

Choose some pupils to help you write the following numbers to the nearest whole:
1.72 rounds to 2
3.26
4.99

10 minutes

Introduction

Individual teaching

Write the following fractions on the chalkboard and ask the pupils to write the fraction and the decimal fraction in their exercise books.

$\frac{7}{10}$

$\frac{4}{10}$

$\frac{6}{100}$

$\frac{76}{100}$

25 minutes **How**

Main activity

Whole class teaching

Explain that 100% equals one whole so when we talk about percentages we mean 'out of a Hundred'.

Teach How? Percentages, as shown left.

Write the following test result as a percentage on the chalkboard:

Farida:
60 out of 100 =

$\frac{60}{100} = 60\%$

Choose some pupils to write these test results as percentages on the chalkboard:

Lami:
95 out of 100 =

Idris:
45 out of 100 =

Write on the chalkboard:

$50\% = \frac{50}{100} = \frac{1}{2}$

$25\% = \frac{25}{100} = \frac{1}{4}$

Ask the pupils:

'How can we find 50% of a number? (Divide by 2)

'How can we find 25% of a number?' (Divide by 4)

Write the following on the chalkboard and ask the pupils to complete the calculations in their exercise books:
50% of 80 =
25% of 80 =
50% of 16 =
25% of 16 =

10 minutes

Plenary

Whole class teaching

Ask the pupils to help you solve this problem on the chalkboard:
'Rakiya scored 75% in a test marked out of 60. How many marks did Rakiya score?'

Explain that pupils need to find a quarter of 60 first, then multiply by 3 to find three quarters.

Week 27: Fractions and decimals

Day 5: Percentage word problems

Learning outcomes

By the end of the lesson, most pupils will be able to:

Round decimal numbers to estimate answers.

Solve word problems involving percentages.

Preparation

Before the lesson:

Read How? Percentage word problems and write the word problems on the chalk-board, as shown below.

How? Percentage word problems

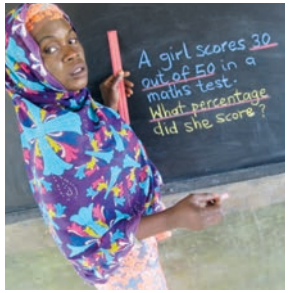

Underline the key information in the first word problem.

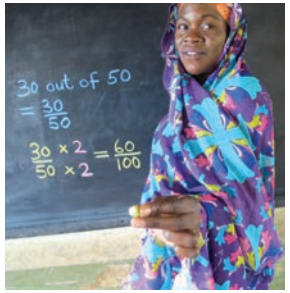

Write the fraction and make an equivalent fraction out of 100.

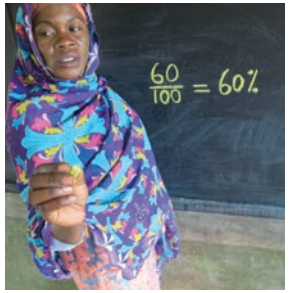

Change the fraction to a percentage.

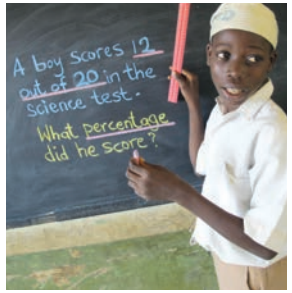

Repeat with the next word problem.

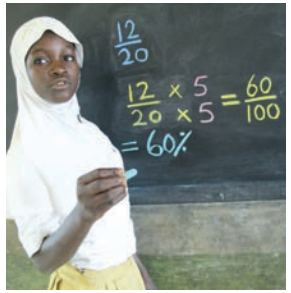

Make an equivalent fraction out of 100 to find the percentage.

15 minutes	15 minutes	20 minutes	How	10 minutes
Daily practice	**Introduction**	**Main activity**		**Plenary**

Pair task

Write the following decimal numbers on the chalkboard and choose some pairs to round them to the nearest whole number:
5.68
7.09
9.99
4.26

Remind the pairs that rounding can help us to estimate the answer to a calculation.

Write:
'48.76 + 59.98 ='
'75.82 – 20.23 ='

Ask the pairs to round the decimal numbers and calculate the estimates in their exercise books.

Whole class teaching

Remind the class that percentage means 'out of a Hundred'.

Choose some pairs to help you solve the following problem on the chalkboard:
'What is 20% of N150?'

Explain that the pupils need to find 10%, then multiply the answer by 2 to find 20%.

Write 'What is 30% of N600?' and ask the pairs to solve the problem in their exercise books.

Pair task

Teach How? Percentage word problems, as shown left.

Read and explain the following:

$\frac{45}{100}$

$\frac{65}{100}$

$\frac{6}{10}$

Ask the pairs to write the answers in their exercise books.

Choose some pairs to explain their answers to the class.

Ask, 'If 20% of the animals went to market, how many animals would be left?'

Ask the pairs to solve this problem in their exercise books and choose a pair to demonstrate the answer on the chalkboard.

Whole class teaching

Ask some pupils to help you to solve this problem on the chalkboard:
'Amina wanted to buy a new hat. It cost N1500. The shopkeeper said she would give Amina a discount of 10%. How much would the hat cost?'

Remind the pupils that they need to find 10% of N1500, then subtract that from N1500.

Grade/
Type of lesson plan

Weekly page

Primary 5, numeracy lesson plans

Lesson
title

Week 28:

Recording temperatures

Words/phrases

Write these words on the chalkboard and leave them there for the week.

bar chart
tally
temperature
thermometer
degrees
Celsius
line graphs
vertical
horizontal
plot
scale
mode
median
range

Learning expectations

By the end of the week:

All pupils will be able to:
Read temperatures on a thermometer.

Most pupils will be able to:
Answer questions about a temperature line graph.

Some pupils will be able to:
Obtain information from a climate graph.

jigawa-5-num-weeks-26-30-closeout.indd 30
11/10/16 1:09 PM

Assessment task

Instructions:

Ask an individual pupil to:

1
Mention different data that can be written on a horizontal axis and a vertical axis.

2
Look at Ngozi's temperature chart and answer the following questions:

'What is measured on the vertical axis?'

'What is measured on the horizontal axis?'

'When did Ngozi's temperature drop?'

Example of a pupil's work

This pupil can:

Read a line graph and answer questions about it.

1 Time, volume, capacity

2 On the vertical axis we measure temperature.

On the horizontal axis we measure time.

Ngozi's temperature dropped at 6 am on the second day.

Lesson title

Week 28: Recording temperatures

Day 1: Recording data

Table

Learning outcomes

By the end of the lesson, most pupils will be able to:

Say appropriate units to measure objects.

Interpret bar and tally charts.

Preparation

Before the lesson:

Read How? Bar chart, as shown below.

Copy the Measure table in today's daily practice on to the chalkboard.

How? Bar chart

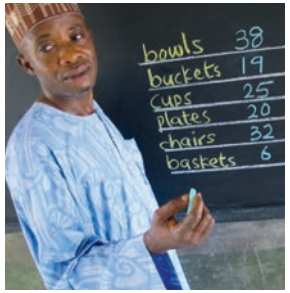

Write the number of objects sold in a plastics shop on the chalkboard.

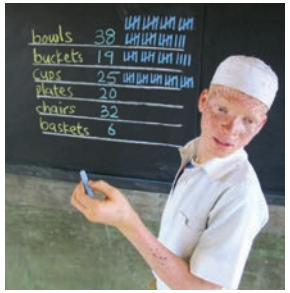

Choose some pairs to represent this as a tally chart.

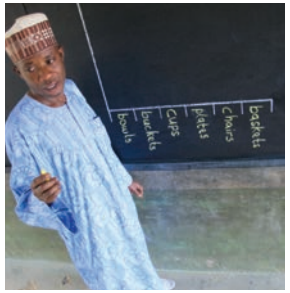

Ask the class to help you represent this as a bar chart.

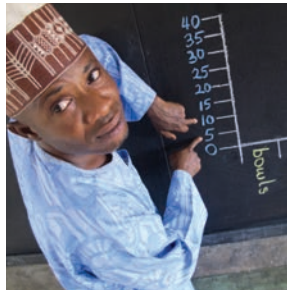

Remind them to think carefully about the scale for the vertical axis.

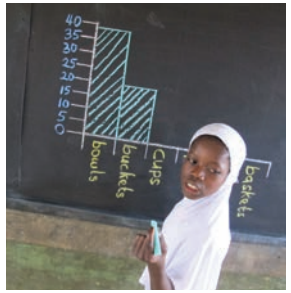

Tell the pairs to line up the bars carefully.

15 minutes | Table

15 minutes | How

20 minutes

10 minutes

Daily practice

Pair task

Write these units of measurement on the chalkboard:
kg g
l ml
km m

Ask the pupils:

'Which unit is used to measure medicine?'

'Which unit is used to weigh a goat?'

Ask the pairs to complete the table below.

Measure table

1kg	____ g
____ l	1000 ml
1km	____ m

Introduction

Whole class teaching

Explain to the class, 'Data means information. Interpreting data means working out what the information is telling you.'

Ask the pupils to say some of the ways they have learned to represent data, eg: tally charts, pictograms, bar charts.

Teach How? Bar chart, as shown left.

Main activity

Pair task

Rub off the number of objects sold in the plastic shop but leave the tally and bar charts on the chalkboard.

Choose some pairs to explain the 'range' and the 'median'. (The range is the difference between the biggest and the smallest numbers. The median is the middle value.)

Write the following questions on the chalkboard and ask the pairs to complete them in their exercise books:

'How many cups and plates were sold?'

'Which object sold the most?'

'Which object sold the least?'

'How many more chairs were sold than baskets?'

'How many objects were sold altogether?'

Remind the pairs to look carefully at the tally and bar charts to find the answers.

Plenary

Whole class teaching

Ask the pupils to say what other data could be represented in a bar chart, eg: favourite foods, test results.

Explain that amounts of rainfall are measured in bar charts so that scientists can see changes in the climate.

Ask the pupils:

'What units of measurement are used for rain?' (ml)

'What do you think will be on the horizontal axis of a bar chart about rainfall?' (eg: months of the year)

Lesson title

Week 28: Recording temperatures

Day 2: Thermometer

Thermometer/Water/Flasks/Cups

Learning outcomes

By the end of the lesson, most pupils will be able to:

Say the value of the units used to measure length.

Estimate and read temperatures with a thermometer.

Preparation

Before the lesson:

Place a thermometer in the classroom.

Have ready very cold water and warm water in thermos flasks and two cups.

Read How? Reading thermometers, as shown below.

How? Reading thermometers

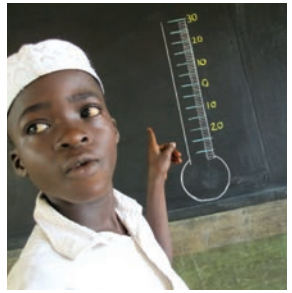

Tell the pupils to look carefully at the scale on the thermometer and read the temperature.

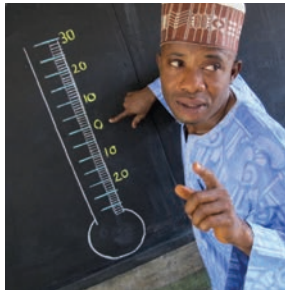

Explain that at zero degrees water freezes and it is very cold.

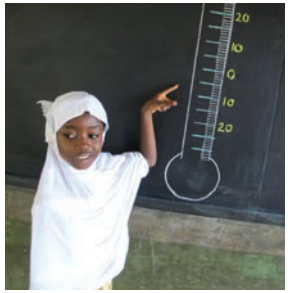

Choose some pupils to point to 15°C, –5°C, 8°C, 24°C and –12°C.

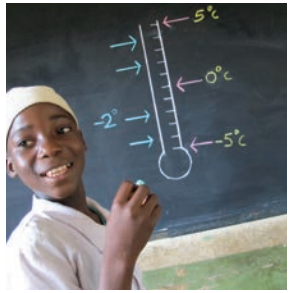

Ask some pupils to read temperatures on another thermometer diagram.

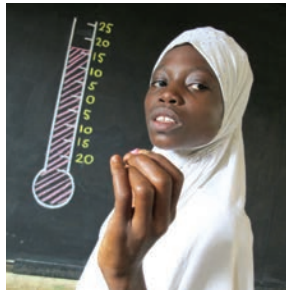

Choose some pupils to shade in the liquid for each temperature.

15 minutes	15 minutes	Thermometer/ Water/Cups	20 minutes	How	Chart/ Thermometer	10 minutes	Thermometer

Daily practice

Pair task

Write on the chalkboard:

- ☐ mm = 1cm
- ☐ cm = 1m
- ☐ m = 1km
- ☐ cm = 1km

Choose some pairs to write in the answers and ask the class to say if they are correct.

Write: 'A mat is 60cm wide and 200cm long. What is the area of the mat?'

Ask the pairs to calculate the answer in their exercise books.

Remind the pairs that we find the area by multiplying the width by the length.

Introduction

Whole class teaching

Explain to the pupils, 'Temperature means how hot or cold something is.'

Show the thermometer to the class and say:

'A thermometer measures the temperature.'

'The liquid inside the thermometer expands and rises as it gets hotter, and shrinks and lowers as it gets cooler.'

Put the thermometer in the cup of cold water and let the class watch the thermometer liquid fall.

Put the thermometer in the cup of hot water and let the class watch the liquid rise.

Main activity

Whole class teaching

Write '°C' on the chalkboard and explain that temperature is measured in degrees Celsius.

Teach How? Reading thermometers, as shown left.

Draw the temperature chart, as shown below, on the chalkboard and ask the groups to copy it into their exercise books.

Temperature chart

Temperature	Estimate	Measure
classroom		
outside		
water		
under the teacher's arm		

Group task

Ask the groups to write in their estimates for each temperature.

Choose some pupils to check the estimates with the thermometer.

Each time, leave the thermometer for 2 minutes before reading the next temperature to allow the liquid to settle.

Plenary

Whole class teaching

Take the groups outside and ask them to say where they think the temperature will be the coolest, eg: in the shade of a tree, and where it will be the hottest.

Check their answers with the thermometer.

Lesson title

Week 28: Recording temperatures

Day 3: Line graphs

Thermometer/ Graph

Learning outcomes

By the end of the lesson, most pupils will be able to:

Say grams as fractions and decimal fractions of a kilogram.

Read a line graph.

Preparation

Before the lesson:

Have ready the thermometer from Week 28, Day 2 (yesterday).

Read How? Reading a line graph and draw Ngozi's body temperature graph from today's main activity on to the chalkboard, as shown below.

How? Reading a line graph

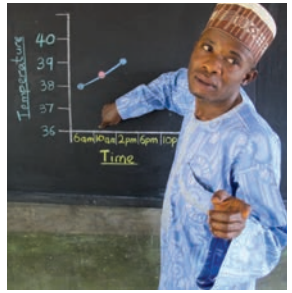

To find Ngozi's temperature at 10am, find the 10am mark along the bottom axis.

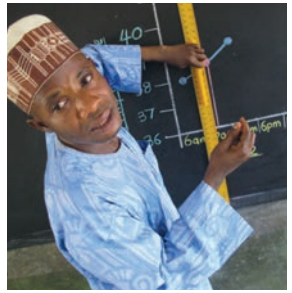

With your finger, follow the line upwards until you reach the graph line.

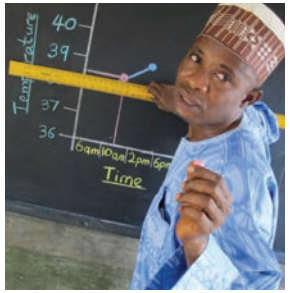

Now, follow the line left until you reach the vertical axis.

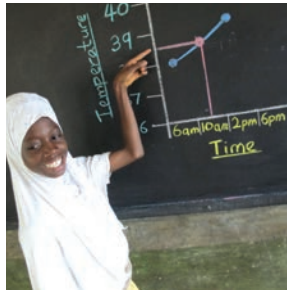

Read the temperature off the graph, ie: 38.5°C

15 minutes | 15 minutes | 20 minutes | How | 10 minutes

Daily practice

Whole class teaching

Ask the class the following questions:

'How many grams are in a kilogram?'

'How many grams are in half a kilogram?'

'How many grams are in a quarter of a kilogram?'

'How many grams are in a tenth of a kilogram?'

Remind the class that we can write grams as decimal fractions of a kilogram.

Say some grams for pupils to write as decimal fractions of a kilogram on the chalkboard, eg: 6704g = 6.704kg

Introduction

Whole class teaching

Remind the pupils that they found the temperature under your arm yesterday.

Say to the pupils:

'This is called body temperature.'

'Normal body temperature is 37°C.'

Explain, 'A line graph is used to plot a set of data over an amount of time.'

Main activity

Pair task

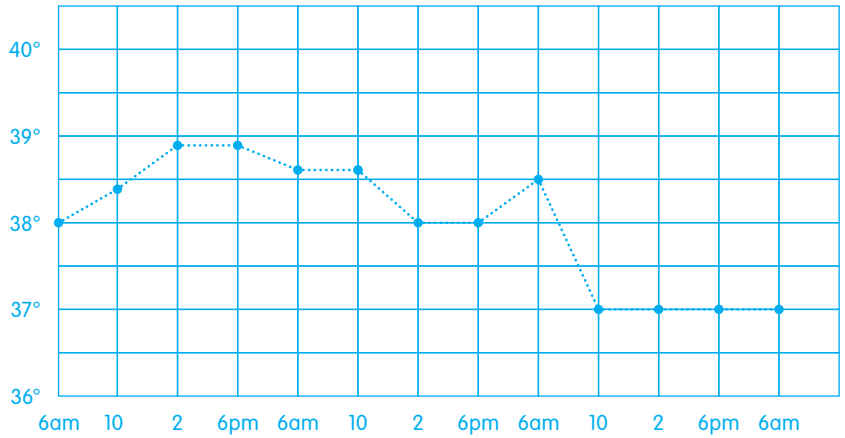

Tell the pupils to look at Ngozi's body temperature graph and explain that this graph plots Ngozi's temperature over three days.

Teach How? Reading a line graph, as shown left.

Ngozi's body temperature graph

Ask pairs to discuss the following questions:

'What was Ngozi's temperature at 2pm?'

'What was her highest temperature?'

Plenary

Whole class teaching

Ask some pairs:

'What happens at zero degrees Celsius?'

'What do you think happens at 100 degrees Celsius?' (Water boils)

Lesson title

Week 28: Recording temperatures

Day 4: A temperature line graph

Table/ Paper

Learning outcomes

By the end of the lesson, most pupils will be able to:

Answer questions about units of temperature.

Answer questions about a temperature line graph.

Preparation

Before the lesson:

Copy the Daily temperatures for Abuja table on to a large piece of paper or card.

Read How? A temperature line graph, as shown below.

How? A temperature line graph

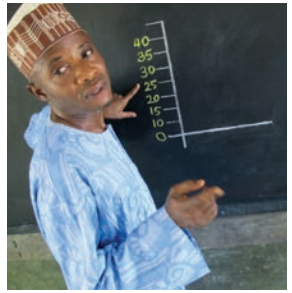

Explain that the vertical axis must start below 15° and end above 38°.

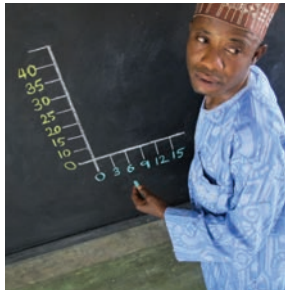

Write the times at regular intervals along the horizontal axis.

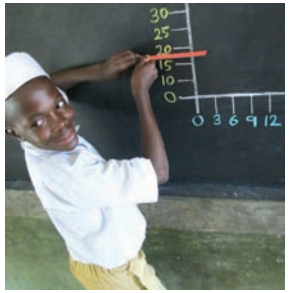

Choose some pupils to help you plot the temperatures.

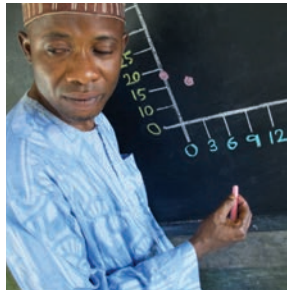

Put a dot where the line from the time meets the line from the temperature.

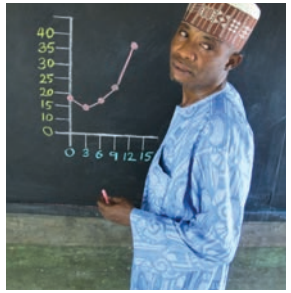

Join the dots and explain that this line is called the 'temperature curve'.

10 minutes | 20 minutes | How | Table | 20 minutes | Graph | 10 minutes | Graph

Daily practice

Pair task

Ask the pairs to discuss the answers to these questions:

'What units are used to measure temperature?'

'What temperature is freezing point?'

'What is the average body temperature?' (37°C)

'What temperature is boiling point?' (100°C)

Introduction

Whole class teaching

Read the Daily temperatures for Abuja table and explain that the temperature in Abuja was recorded every three hours.

Say to the pupils, 'We are going to represent this information as a temperature line graph.'

Draw the vertical and horizontal axes on the chalkboard.

Teach How? A temperature line graph, as shown left.

Daily temperatures for Abuja table

Time hours	00	03	06	09	12	15	18	21	24
Temp °C	18	15	18	24	38	34	26	23	20

Main activity

Group task

Tell the groups to look at the temperature line graph and ask:

'When is the hottest time of the day?'

'Why is it hot at this time?' (The sun is high in the sky)

'When is the coolest time?'

'Why is it cool at this time?' (It is night time)

Write these questions on the chalkboard:

'When is a good time to walk to the market?'

'When is the sun starting to go down?'

Ask the groups to write the answers in their exercise books.

Encourage them to give a reason for their answers, eg: '9.00 is a good time to walk to the market because it is still cool.'

Plenary

Whole class teaching

Choose some groups to say their answers and reasons to the class and ask the class to say if they agree.

Say some times and ask some pupils to point to the temperatures for those times on the temperature line graph.

Lesson title

Week 28: Recording temperatures

Day 5: Climate graph

Table/Paper/ Questions/Ruler

Learning outcomes

By the end of the lesson, most pupils will be able to:

Say the value of the units for measuring time.

Obtain information from a climate graph.

Preparation

Before the lesson:

Draw the Lagos climate table, as shown opposite, on a large piece of paper.

Write the questions from today's main activity on the chalkboard.

Read How? Climate graph, as shown below, and find a large piece of paper to draw on and a ruler.

How? Climate graph

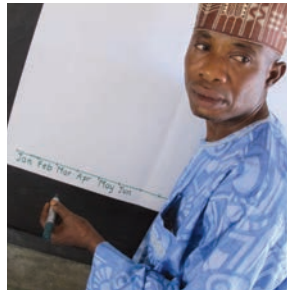

Draw a horizontal line on the paper with the ruler, marking months at regular intervals.

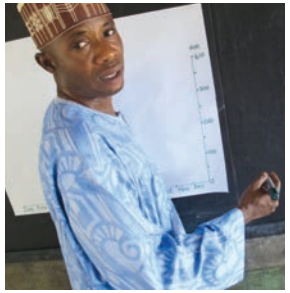

Choose a scale for rainfall. Write it on a vertical line on the right-hand side.

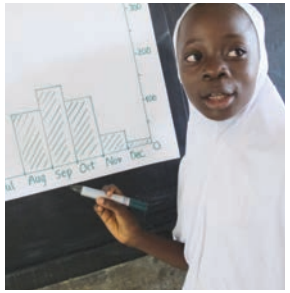

Choose pupils to draw and shade in the bars carefully.

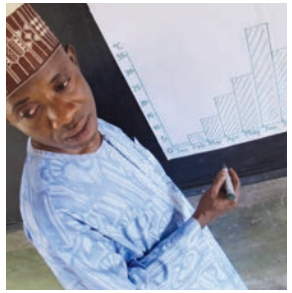

Choose a scale for temperature. Write it on a vertical line on the left-hand side.

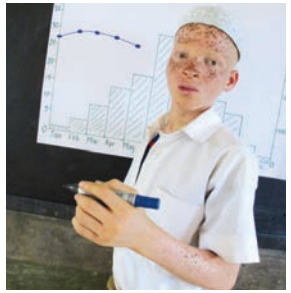

Ask pupils to plot the temperatures. Join the dots to make the temperature curve.

15 minutes	15 minutes	Table	20 minutes	How	Questions/ Graph	10 minutes	Graph

Daily practice

Pair task

Write the following on the chalkboard and choose some pairs to fill in the missing numbers:

- ☐ seconds = 1 minute
- ☐ minutes = 1 hour
- ☐ hours = 1 day
- ☐ days = 1 week
- ☐ weeks = 1 year

Ask the pupils:

'Which months have 30 days?'

'Which have 31 days?'

'How many days are there in February?'

Introduction

Pair task

Tell the pupils that the Lagos climate table, as shown below, shows the average amount of rainfall measured in millimetres that Lagos gets each month. It also shows the average temperature for each month measured in degrees Celsius.

Ask the pairs to say the ranges for the temperatures and the rainfall and discuss what they notice, ie: a larger range for the rainfall.

Lagos climate table

	Jan	Feb	Mar	Apr	May	Jun	Jul	Aug	Sep	Oct	Nov	Dec
Rain mm	10	40	85	150	200	320	240	120	160	125	40	15
Temp °C	27	29	29	28	27	26	25	25	26	26	27	27

Main activity

Whole class teaching

Say to the pupils:

'A climate graph is a bar chart with a line graph.'

'The temperature is shown on the line graph and the rainfall on the bar chart.'

Teach How? Climate graph, as shown left.

Group task

Read the following questions on the chalkboard and ask the groups to find the answers by looking at the graph on the chalkboard:

'Which months are the hottest?'

'What is the temperature in the driest month?'

'Which month is the wettest?'

'What is the weather like in June?'

Plenary

Whole class teaching

Ask different groups to explain their answers to the class using the climate graph.

Ask the class to say what they notice about the temperature as the weather gets a lot wetter, ie: it cools slightly.

Keep the climate graph for the following week.

Grade/
Type of lesson plan

Lesson
title

Weekly page

Primary 5, numeracy lesson plans

Week 29:

Climate graphs

Words/phrases

Write these words on the chalkboard and leave them there for the week.

climate graph
negative numbers
temperature curve
range
moisture
Atlantic Ocean
annual rainfall
equator
mode
total
horizontal axis
vertical axis

Learning expectations

By the end of the week:

All pupils will be able to:
Obtain information from a climate graph.

Most pupils will be able to:
Draw a climate graph.

Some pupils will be able to:
Compare climate graphs from different countries and say how they are different.

Assessment task

Instructions:

Ask an individual pupil to:

1
Explain when temperatures during the day are high and when they are low.

2
Explain activities they can do when the temperature is high or low.

3
Look at the climate table for London, shown on Day 3, and ask the following questions:

'When is the temperature the warmest?'

'When does London have the most rainfall?'

Example of a pupil's work

This pupil can:

Explain different temperatures at different times of the day.

Explain activities they can do when the temperature is cool.

Find information in a climate table.

1 Temperatures are low during the night and early morning.

Temperatures are high during the day, mainly at 1.00 pm.

2 6 am = working at the house or at the farm.

10 am = learning at school.

5 pm = sports activities.

11 pm = sleeping.

3 The most rainfall is in November

The highest temperature is in July.

Lesson title

Week 29: Climate graphs

Day 1: Maiduguri climate graph

Graph/Thermometer/Table/Paper/Rulers

Learning outcomes

By the end of the lesson, most pupils will be able to:

Solve temperature problems involving negative numbers.

Draw a climate graph.

Preparation

Before the lesson:

Have ready the Lagos climate graph and the thermometer from Week 28.

Draw the Maiduguri climate table and read How? Climate graph, as shown below.

Find some large pieces of paper and rulers, enough for the class graph and for each group.

How? Climate graph

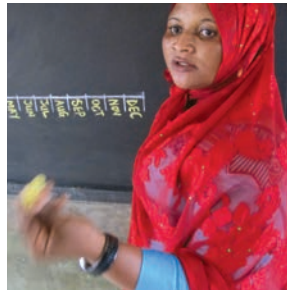

Draw a horizontal line on the paper with the ruler, marking months at regular intervals.

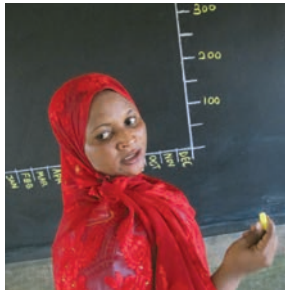

Write the rainfall scale on the right-hand side.

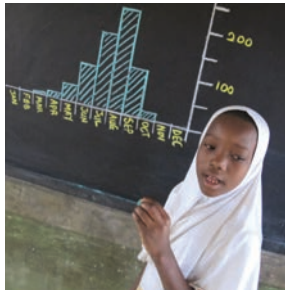

Choose some pupils to draw and shade in the bars carefully.

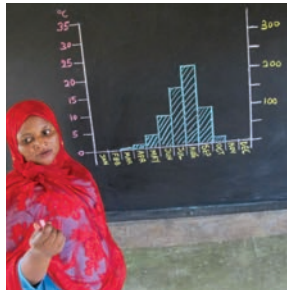

Write the temperature scale on the left-hand side of the graph.

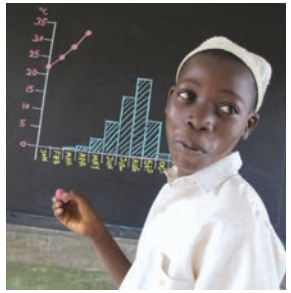

Ask some pupils to plot the temperatures. Join the dots to make the temperature curve.

15 minutes	Thermometer	15 minutes	Graph	20 minutes	How	Table/Paper/ Rulers	10 minutes	Graph

Daily practice

Pair task

Choose a pair to take the thermometer outside and record the temperature.

Repeat each day this week, and keep each day's recording for Day 5.

Write these temperatures on a line on the chalkboard:
–5 –4 –3 –2 –1 0 1 2 3 4 5 6

Write these questions on the chalkboard:

'The temperature rises by 9 degrees from –4°C. What is the temperature?'

'The temperature falls by 8 degrees from 5°C. What is the temperature?'

Introduction

Whole class teaching

Look at the Lagos climate graph with the pupils and ask:

'What do we write on the horizontal axis?'

'Where do we write the temperature?'

'Where do we write the amount of rainfall?'

Main activity

Group task

Explain that the pupils are going to make a climate graph for Maiduguri.

Read the Maiduguri climate table, below, with the pupils and teach How? Climate graph, as shown left.

Use the same scale as the climate graph for Lagos, made last week (Week 28). Give each group a large piece of paper.

Help the groups to draw the horizontal axis for the months with the rulers.

Tell the groups to write each month carefully.

Remind the groups how to draw the vertical axes and label the right-hand side 'mm' and the left-hand side '°C'.

Tell them to label the rainfall in Hundreds and the temperature in fives.

Tell the groups to look carefully at the Maiduguri climate table and draw bars for the rainfall.

Tell them to plot the temperature and put a dot where the month line meets the temperature line.

Maiduguri climate table

	Jan	Feb	Mar	Apr	May	Jun	Jul	Aug	Sep	Oct	Nov	Dec
Rain mm	0	0	2	10	30	80	160	220	100	15	0	0
Temp °C	22	25	29	34	33	30	28	26	27	28	25	23

Plenary

Whole class teaching

Ask each group to show their graph and ask the class to say if it is correct.

Ask the groups to look at the graphs and say which months are the driest and which month is the hottest in Maiduguri.

Keep the class graph for the next day and Day 4.

Lesson title

Week 29: Climate graphs

Day 2: Comparing climates

Thermometer/Graphs/Table/Map

Learning outcomes

By the end of the lesson, most pupils will be able to:

Solve temperature problems involving negative numbers.

Compare two climate graphs and say how the climate is different in each one.

Preparation

Before the lesson:

Have ready the thermometer, Maiduguri climate graph and table from yesterday and the Lagos climate graph and table from Week 28, Day 5.

Read How? Different climates and draw a map of Africa on the chalkboard, showing Nigeria, as shown below.

How? Different climates

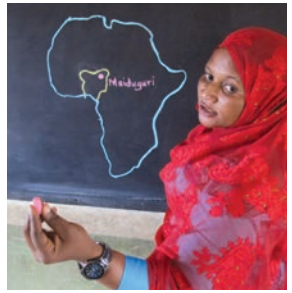

Point to Maiduguri. Ask a pupil to label the winds that blow over it.

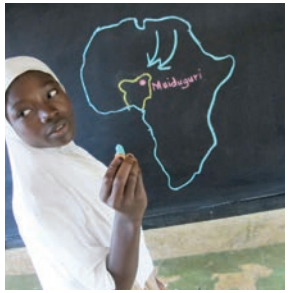

Explain that these north-east winds come from the desert and are hot and dry.

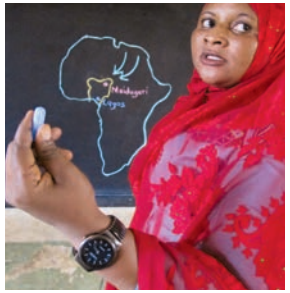

Point to Lagos. Ask a pupil to label the winds that blow over it.

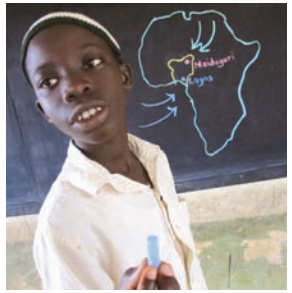

Explain that these south-west winds come from the ocean and are very warm and wet.

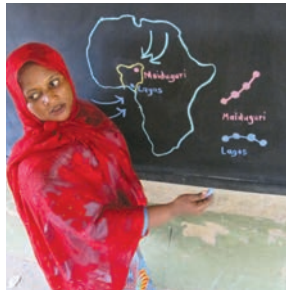

Notice how the bars and temperature curves are different on the two graphs.

15 minutes	Thermometer	15 minutes	Graphs/ Table	20 minutes	How	Graphs	10 minutes

Daily practice

Pair task

Choose a pair to take the thermometer outside and record the temperature. Keep this for Day 5.

Ask the pairs to draw a temperature line from –10°C to 20°C in their exercise books.

Ask the pairs to answer the following questions using their temperature lines:

'Which of these temperatures is the highest?'

–4°C or –2°C
–8°C or 4°C
–9°C or 9°C

Introduction

Pair task

Show the class the Maiduguri climate graph and the climate table.

Ask the pairs to say some of the information they show, eg: the driest months.

Ask the pupils:

'When is the dry season?'

'What happens to the temperature curve in the middle of the year?'

'Why do you think it dips?' (More rain and cloud makes the air cooler)

Choose some pairs to write the ranges for the temperature and the rainfall on the chalkboard.

Main activity

Whole class teaching

Teach How? Different climates, as shown left.

Write the following questions on the chalkboard, read and explain them:

'Why is the climate hotter in Maiduguri?'

'Why is it wetter in Lagos?'

'Where is the largest rainfall range?'

'Where is the largest temperature range?'

Tell the pupils to look at the Maiduguri and Lagos climate graphs to find the answers.

Group task

Ask the groups to discuss the answers to the questions and write them in their exercise books.

Choose some groups to share their answers with the class.

Explain to the pupils:

'Maiduguri has hot dry winds blowing from the desert in the north-east, which means there are very few clouds so the sun is very strong.'

'Lagos has warm winds from the south-west, which pick up moisture from the ocean. This moisture forms heavy clouds, making Lagos wetter with less sunshine.'

Plenary

Group task

Ask the groups to find the modes for the temperatures and rainfall for Lagos and Maiduguri.

Ask the groups questions about the climate graphs, eg:

'Which is the wettest place in June?'

'Which is the hottest place in June?'

'Which place has the highest temperature?'

Lesson title

Week 29: Climate graphs

Day 3: London climate graph

Thermometer/Graphs/Table/Paper/Ruler

Learning outcomes

By the end of the lesson, most pupils will be able to:

Order negative and positive numbers.

Read a climate graph for London and say how London's climate is different from Nigeria's.

Preparation

Before the lesson:

Have ready the thermometer, the Maiduguri and Lagos climate graphs from Day 2.

Draw the London climate table and read How? London climate graph, as shown below.

Find a large piece of paper and a ruler.

How? London climate graph

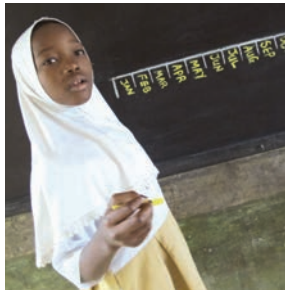

Choose some pupils to label the horizontal axis on the paper.

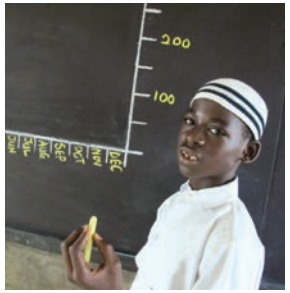

Label the rainfall axis.

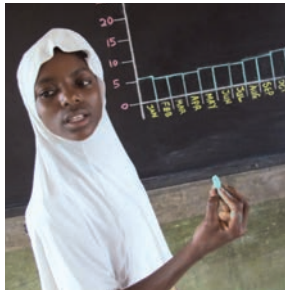

Choose some pupils to draw the bars (they will be very small).

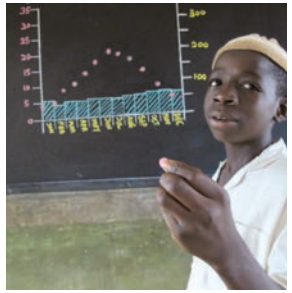

Label the temperature axis and choose some pupils to plot the temperature.

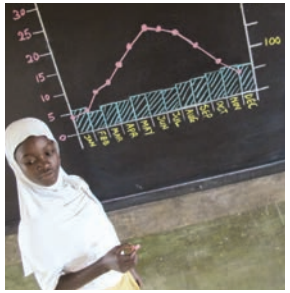

Join the dots to make the temperature curve.

15 minutes	Thermometer	15 minutes	Table/ Graph	20 minutes	How	Graph/ Table	10 minutes	Graphs

Daily practice

Pair task

Choose a pair to take the thermometer outside and record the temperature. Keep it for Day 5.

Write each of these sets of temperatures vertically on the chalkboard:

2°C, –8°C, –1°C, –6°C, –4°C

16°C, 18°C, –15°C, –5°C

6°C, 10°C, –10°C, 1°C, 0°C

Ask the pairs to order each set vertically, with the highest number at the top, in their exercise books.

Choose some pairs to write their answers on the chalkboard.

Introduction

Whole class teaching

Ask if any of the pupils know where London is.

Explain that London is a city in England and ask, 'What do you think the climate is like in London?'

Show the pupils the London climate table and explain that they are going to make a climate graph for London.

Teach How? London climate graph, as shown left.

Main activity

Group task

Ask the groups to look carefully at the London climate graph and table and say one thing they have noticed to the class.

Explain to the pupils:

'London is cooler than Nigeria because it is further from the Equator.'

'It rains every month because it is close to the Atlantic Ocean and the winds come from the west.'

London climate table

	Jan	Feb	Mar	Apr	May	Jun	Jul	Aug	Sep	Oct	Nov	Dec
Rain mm	56	39	46	45	49	50	48	53	56	60	61	58
Temp °C	4	5	7	10	13	17	19	18	16	12	7	5

Explain to the pupils:

'There are four seasons in England.'

'The three coldest months are the winter.'

'The three hottest months are the summer.'

'The three months before the summer are the spring.'

'The three months before the winter are the autumn.'

Ask the groups to write the seasons in their exercise books with the correct months next to each one and the temperature for each month.

Plenary

Group task

Tell the groups to look at the climate graphs for Lagos, Maiduguri and London.

Ask them to say how the climate in London is different from the others.

Encourage them to mention the amounts of rainfall and the temperature.

Lesson title

Week 29: Climate graphs

Day 4: What is the climate in Kano?

Table/Paper/ Rulers/Graphs

Learning outcomes

By the end of the lesson, most pupils will be able to:

Add and subtract negative and positive numbers.

Obtain and compare information from climate graphs.

Preparation

Before the lesson:

Draw the Kano climate table, as shown opposite, on the chalkboard.

Read How? Making a climate graph, as shown below, and find some large pieces of paper and rulers, enough for each group to have one.

Have ready the Lagos and Maiduguri climate graphs from Day 2.

How? Making a climate graph

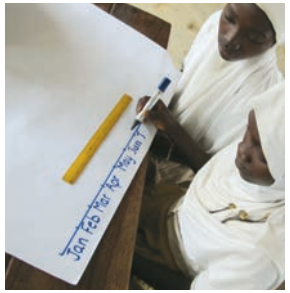

Check that the groups write the months at equal intervals.

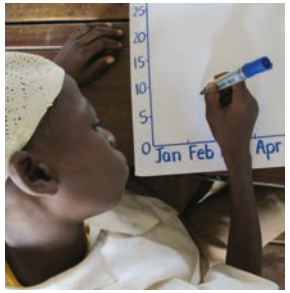

Check that the temperature scale goes up in fives at regular intervals.

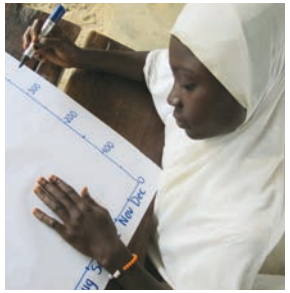

Check that the rainfall scale goes up in Hundreds at regular intervals.

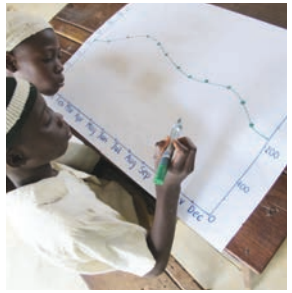

Help the pupils to plot the temperatures and make the temperature curve line.

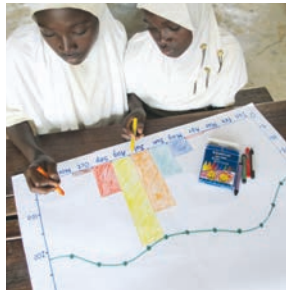

Check that the bars are correct and shaded in.

15 minutes	Thermometer	15 minutes	Table	20 minutes	How	Paper/ Rulers	10 minutes	Graphs

Daily practice

Pair task

Choose a pair to take the thermometer outside and record the temperature. Keep this for Day 5.

Ask the pairs to draw a number line from –9 to 4°C in their exercise books.

Write the following sums on the chalkboard:

–5 – 4 =
–2 – 3 =
5 – 7 =
–3 + 7 =
–2 + 5 =

Ask the pairs to use their number lines to find the answers and write them in their exercise books.

Introduction

Pair task

Tell the class to look at the Kano climate table.

Explain that they are going to use this information to make their own climate graphs for Kano.

Ask the pupils:

'What will be on the horizontal axis?'

'Where will you put the temperature scale?'

'Where will you put the rainfall scale?'

Main activity

Whole class teaching

Ask the pupils to discuss what they think the temperature curve will look like. (It will rise slightly in the middle)

Give each group a piece of paper and a ruler.

Teach How? Making a climate graph, as shown left.

Group task

Ask the groups the following questions:

'When is the dry season?'

'What happens to the temperature curve in the middle of the year?'

'Why do you think it dips?'

'Which month gets the most rainfall?'

'Which is the driest month?'

Kano climate table

	Jan	Feb	Mar	Apr	May	Jun	Jul	Aug	Sep	Oct	Nov	Dec
Rain mm	0	0	1	10	52	113	193	257	113	13	0	0
Temp °C	22	24	28	31	30	28	26	25	26	27	25	22

Plenary

Whole class teaching

Display one of the Kano climate graphs with the Lagos and Maiduguri climate graphs.

Ask the pupils to say what they notice about the climate graphs.

Ask them to say which climate graphs are similar and why they think this is, eg: Maiduguri and Kano have similar climates because they are both in northern Nigeria.

Lesson title

Week 29: Climate graphs

Day 5: Snow in Toronto

Recordings/Graph/Table/Paper

Learning outcomes

By the end of the lesson, most pupils will be able to:

Record daily temperatures on a line graph and say what they notice.

Discuss different climates using a climate graph.

Preparation

Before the lesson:

Write the temperature recordings made this week on the chalkboard.

Draw the Toronto climate graph and the table, as shown opposite on a large piece of paper.

Read How? Reading a climate graph, as shown below.

How? Reading a climate graph

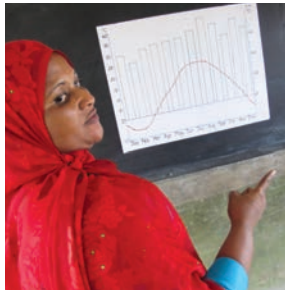

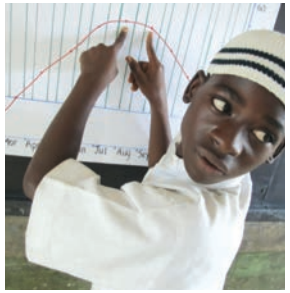

Which months have snow?

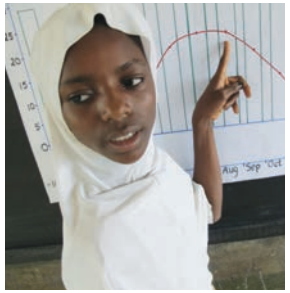

How much rain falls in the warmest month?

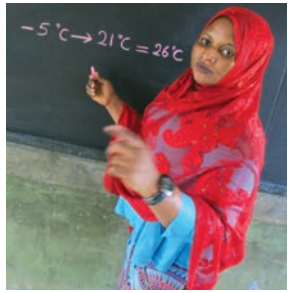

What is the weather like in August?

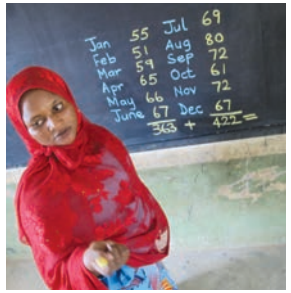

What is the temperature range?

What is the total annual rainfall?

15 minutes	Recordings	15 minutes	Table	20 minutes	Graph	How	10 minutes	Graph

Daily practice

Pair task

Ask the pupils what they notice about the temperature recordings made this week.

Ask, 'What would the temperature curve look like on a climate graph?'

Choose some pairs to help you record the temperatures on a simple line graph.

Write the days on the horizontal axis and a temperature scale on the vertical axis.

Ask the pairs to say what each temperature would be if it was 35°C less.

Introduction

Whole class teaching

Look at the Toronto climate table with the class.

Ask the pupils:

'What do you notice about the temperatures?'

'What do you think happens to the rain at these temperatures?' (The winds are very cold, so the rain freezes and falls as snow.)

'What do you notice about the rainfall?' (It rains every month.)

Main activity

Whole class teaching

Ask the class to say what they think the Toronto temperature curve will look like.

Show the class the Toronto climate graph.

Ask the pupils:

'How is the temperature scale different from the other climate graphs we have seen?' (It starts at minus 10.)

'How is the rainfall scale different?'

Group task

Discuss the questions in How? Reading a climate graph, as shown left.

Explain that the 'total annual rainfall' means the amount of rain that falls in one year.

Ask the groups to write the answers to the questions in their exercise books.

Plenary

Whole class teaching

Tell the pupils to look at the Toronto climate graph and ask:

'When do you think the snow starts to melt?' (In March when the temperature starts to rise above zero.)

'What problem might this cause?' (Snow that has been there for three months can cause flooding as it melts.)

Toronto climate table

	Jan	Feb	Mar	Apr	May	Jun	Jul	Aug	Sep	Oct	Nov	Dec
Rain mm	55	51	59	65	66	67	69	80	72	61	72	67
Temp °C	–5	–6	0	7	13	18	21	20	16	10	4	–2

Grade/
Type of lesson plan

Weekly page

Primary 5, numeracy lesson plans

Lesson
title

Week 30:

Revision

Words/phrases

Write these words on the chalkboard and leave them there for the week.

analogue
digital
am
pm
vertically
addition
subtraction
multiplication
grid method
division
remainder
scales

Learning expectations

By the end of the week:

All pupils will be able to:
Use the shorter methods to add and subtract.

Most pupils will be able to:
Choose and use a method to multiply and divide.

Some pupils will be able to:
Use the correct calculations to solve two-step word problems.

Assessment task

Instructions:

Ask an individual pupil to:

1
Solve the following sums using the vertical method:
456 + 352 =
675 – 342 =

2
Solve the following sums using any method:
45 x 0.75 =
588 ÷ 6 =

3
Solve the following word problem:
Five women sell 255 oranges each. They sell each orange for N20. How many oranges did they sell altogether? How much did each of the women earn?

Example of a pupil's work

This pupil can:

Add and subtract three-digit numbers using the vertical method.

Multiply decimal numbers.

Divide large numbers.

Solve a two-step word problem.

1 456 + 352 = 808 675 - 342 = 333

```
  456        675
+ 352      - 342
  808        333
  1
```

2 45 × 0.75 = 33.75

×	0.7	0.05
40	28	2
5	3.5	0.25

28 + 2 + 3.5 + 0.25 = 33.75

588 ÷ 6 = 98

```
588
-300   50×6
288
-240   40×6
 48
-48    8×6
  0
```

50 + 40 + 8 = 98

3 255 × 5 = 1275
The women sold 1275 oranges.
1275 × 20 = 25 500
25 500 ÷ 5 = 5100
Each woman earns ₦5100

Lesson title

Clock/
Word problems

Week 30: Revision

Day 1: Time

Learning outcomes

By the end of the lesson, most pupils will be able to:

Tell the time on an analogue clock.

Solve time problems using a number line.

Preparation

Before the lesson:

Find a large analogue clock.

Read How? Time number lines and write the word problems on the chalkboard, as shown below.

How? Time number lines

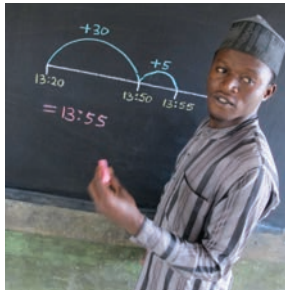

Calculate: 'If it is 13:20 now, what will the time be in 35 minutes?'

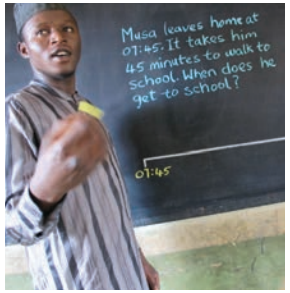

Read the problem and draw a number line.

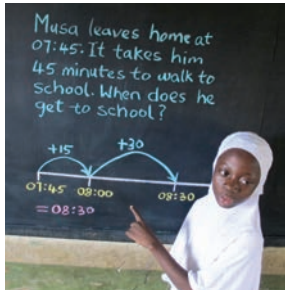

Explain how to expand the minutes to cross the hour boundary.

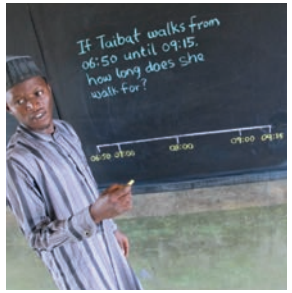

Read the problem. Draw a number line and mark on the hours crossed.

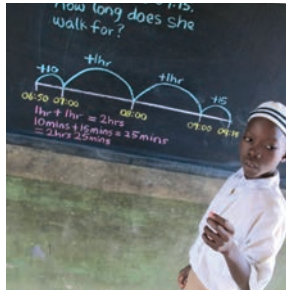

Count the times for each jump on the number line. Add up the times.

15 minutes	Clock	15 minutes	20 minutes	How	Word problems	10 minutes

Daily practice

Whole class teaching

Hold up the large analogue clock.

Ask the class to say the time as you move the hands to different places on the clock.

Make quarter past 2 and explain that the clock is 20 minutes fast. Ask, 'What is the real time?'

Make 20 to 9 and explain that the clock is 25 minutes slow. Ask, 'What is the real time?'

Repeat with other fast and slow times.

Ask the pupils to explain the meaning of 'am' and 'pm'.

Introduction

Whole class teaching

Remind the class:

'Digital time does not break up the 24 hours of the day into two halves.'

'It does not use "am" or "pm". Instead it counts from 1 to 24.'

Ask the pupils to help you write a chart with digital times next to analogue clock times, eg:
1am = 01:00
2am = 02:00
3am = 03:00

Explain that when we reach pm times we keep counting to 24 (1pm = 13:00).

Main activity

Whole class teaching

Remind the class that time problems can be solved using a number line.

Teach How? Time number lines, as shown left.

Write the following word problems on the chalkboard. Read and explain them:

'A bus leaves at 9:45 and arrives at 11.20. How long is the journey?'

'Sabo reads for 45 minutes. He starts at 10:40. When does he finish?'

'The clock says 02:15. It is 50 minutes slow. What is the real time?'

Group task

Ask the groups to complete the problems in their exercise books using number lines.

Tell the groups to expand the minutes to make them easier to count on.

Plenary

Whole class teaching

Choose some groups to draw the number lines they used for the word problems on the chalkboard.

Ask them to explain their calculations and ask the other groups if they agree.

Lesson
title

Week 30: Revision

Day 2: Addition and subtraction

Analogue clock/Digital clock
Calculations

Learning outcomes

By the end of the lesson, most pupils will be able to:

Convert analogue times to digital.

Use the shorter methods to add and subtract three-digit numbers.

Preparation

Before the lesson:

Have ready an analogue clock and a digital clock (eg: on a mobile phone).

Read How? Shorter methods for addition and subtraction and write the calculations on the chalkboard, as shown below.

How? Shorter methods for addition and subtraction

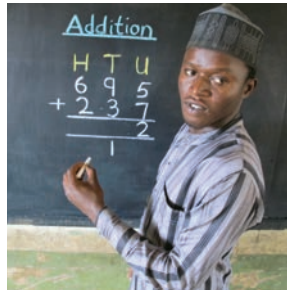

Add the units (12). Put 2 in the U column and carry the 10.

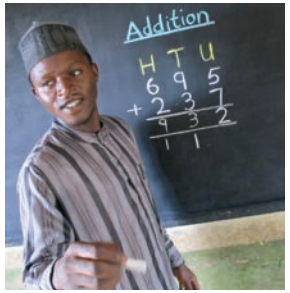

Add the Tens (130). Put 3 in the T column. Carry the 100 and add the H column.

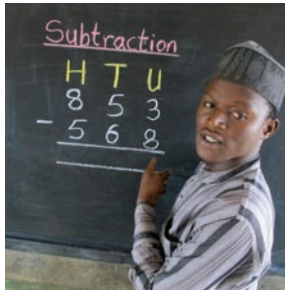

Look at the numbers that are not possible to subtract.

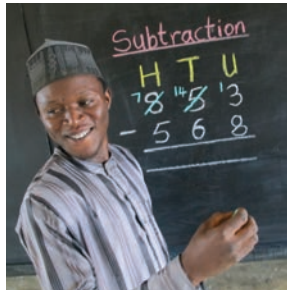

Remind the pupils how to rename the next place value digit.

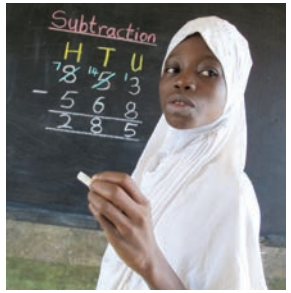

Subtract each column.

15 minutes	Clocks	15 minutes	How	20 minutes	Word problems	10 minutes
Daily practice		**Introduction**		**Main activity**		**Plenary**

Pair task

Explain to the pupils:

'On the analogue clock, the hour is broken into two halves.'

'There are 30 minutes "past" the hour and 30 minutes "to" the hour.'

'On the digital clock, all the 60 minutes are counted, so 25 to 7 o'clock is 06:35 because 35 minutes have passed since 6 o'clock.'

Write some analogue times on the chalkboard and ask the pairs to convert them to digital in their exercise books, eg:
10 past 6
20 to 9

Whole class teaching

Teach How? Shorter methods for addition and subtraction, as shown left.

Repeat with different calculations to ensure the pupils remember the methods.

Group task

Read and explain the following word problems on the chalkboard:

'A bus travels 294km one day and 397km the next day. How many kilometres does it travel altogether?'

'There are 368 boys and 584 girls in a school. How many pupils are there altogether?'

'Nura has 585 carrots. Kabiru has 396 carrots. How many more carrots has Nura got?'

Ask the groups to discuss the calculations needed to complete each problem.

Ask the groups to complete the problems in their exercise books.

Remind them to set out their calculations vertically and use the shorter methods for addition and subtraction.

Whole class teaching

Write this problem on the chalkboard:
'At 11am, 345 guests are at a wedding. An hour later, 276 more guests arrive. Two hours later, 250 guests leave. How many guests are there now?'

Discuss the calculations needed. Choose some pupils to help you complete them on the chalkboard.

Lesson title

Week 30: Revision

Day 3: Multiplication

Word problems/
Digital clock

Learning outcomes

By the end of the lesson, most pupils will be able to:

Convert analogue times to 24-hour digital times.

Solve multiplication word problems using the grid and vertical methods.

Preparation

Before the lesson:

Copy the word problems from today's main activity on to the chalkboard.

Have ready a digital clock.

Read How? Multiplication methods, as shown below.

How? Multiplication methods

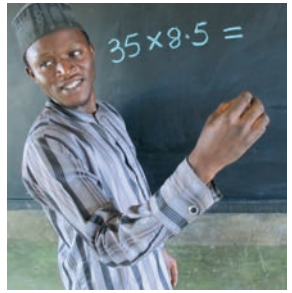

Write the calculation on the chalkboard.

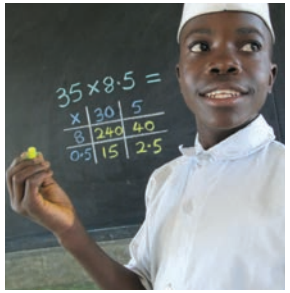

Invite some pupils to complete the calculation in a multiplication grid.

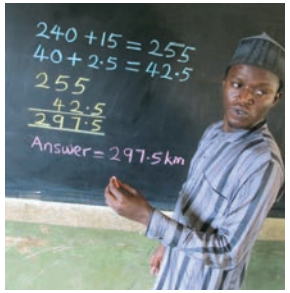

Add up the amounts.

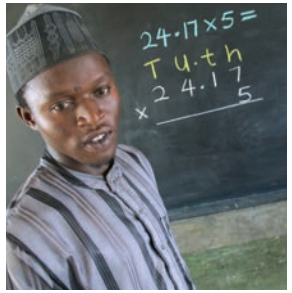

Remind the pupils that they can also use the vertical method to multiply.

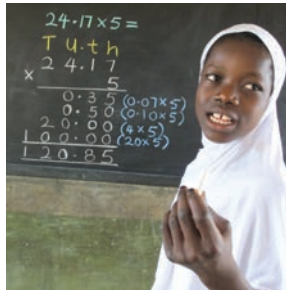

Set out the numbers in the correct place value to calculate the answer.

10 minutes	Clock	15 minutes	How	25 minutes	Word problems	10 minutes

Daily practice

Whole class teaching

Show the class a digital clock.

Explain, 'In digital time, midnight is the very beginning of the new day so we start counting again from zero.'

Write the following on the chalkboard:
'5 past midnight = 00:05'

Write some analogue times and choose some pairs to say and write them as digital times, eg:
10 past 6am = 06:10
25 past 7pm = 19:25
quarter past 9am = 09:15
10 to 7am = 06:50

Introduction

Whole class teaching

Write the following on the chalkboard:
'Umaru walks 8.5km every day for 35 days. How far does he walk altogether?'

Ask, 'What calculation is needed to complete this problem?' (Multiplication)

Remind the pupils that they can use the grid method and the vertical method to multiply larger numbers.

Teach How? Multiplication methods, as shown left.

Main activity

Group task

Ask the groups to discuss and complete the following word problems in their exercise books, choosing either method:

'One sack of rice weighs 6.5kg. What do 42 sacks weigh?'

'A child's meal costs N150.50. How much will 8 meals cost?'

'Asabe earns N425.30 each day. How much will she earn in 7 days?'

'A sack of apples holds 32 apples. How many apples are there in 16 sacks?'

Ask each group to explain the answer to a different problem on the chalkboard and ask the other groups to say if they are correct.

Plenary

Whole class teaching

Remind the pupils that 0.5 is the same as a half and 0.25 is the same as a quarter.

Choose some pupils to work out the answers to the following calculations and explain how they did them:
0.5 x 8 =
0.25 x 64 =

Week 30: Revision

Day 4: Division

Learning outcomes

By the end of the lesson, most pupils will be able to:

Say the multiplication fact needed to solve a division sum.

Use repeated subtraction to calculate division with larger numbers.

Preparation

Before the lesson:

Copy the calculations from today's main activity on to the chalkboard.

Read How? Shorter division, as shown below.

How? Shorter division

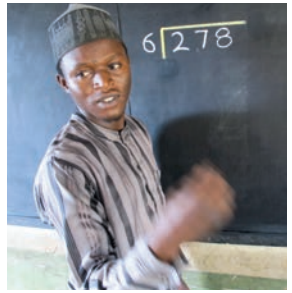

Set out the sum shown as a short division sum.

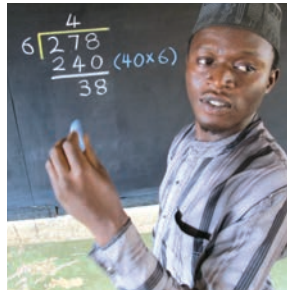

Demonstrate where to write the 4 Tens from 40 x 6 = 240.

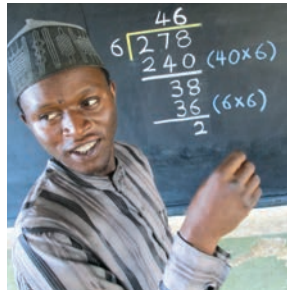

Demonstrate where to write the 6 Units from 6 x 6 = 36.

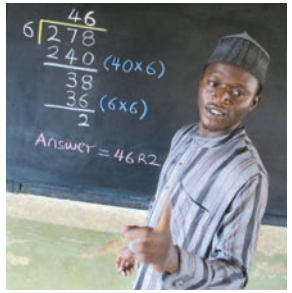

Explain that 2 cannot be divided by 6 so it is a remainder.

10 minutes	15 minutes	How	25 minutes	Calculations	10 minutes

Daily practice

Pair task

Ask the pairs questions from the times tables they have learned this year, eg:
7 x 8 =
6 x 6 =
5 x 7 =

Ask, 'Which multiplication fact will help us solve 54 divided by 6?' (9 x 6)

Write the following sums on the chalkboard:
27 ÷ 3 =
36 ÷ 6 =
25 ÷ 5 =
18 ÷ 2 =

Choose some pairs to say which multiplication fact will help solve each sum.

Introduction

Whole class teaching

Remind the class that they can use repeated subtraction to solve division sums.

Explain that they have also learned to set sums out in the shorter division method.

Teach How? Shorter division, as shown left.

Main activity

Whole class teaching

Read the following calculations on the chalkboard for the groups to complete in their exercise books:
49 ÷ 7 =
182 ÷ 14 =
484 ÷ 4 =
154 ÷ 5 =

Tell them to choose any of the division methods they know to complete the calculations.

Plenary

Whole class teaching

Choose two groups to explain a different calculation on the chalkboard.

Ask the pupils to say some words that mean 'divide' and write them on the chalkboard, eg: share, groups of.

Week 30: Revision

Day 5: Word problems

Learning outcomes

By the end of the lesson, most pupils will be able to:

Read scales on measuring equipment.

Solve word problems with more than one step.

Preparation

Before the lesson:

Copy the word problems from today's main activity on to the chalkboard.

Read How? Reading scales and draw some scales on the chalkboard, as shown below.

How? Reading scales

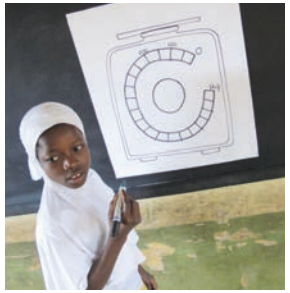

Ask, 'What is this scale counting in?' Choose some pupils to label the divisions.

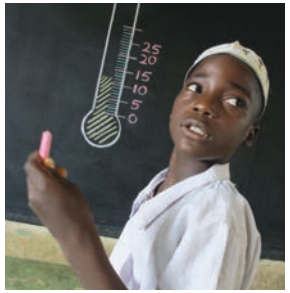

Ask, 'What is this scale counting in?' Choose some pupils to label the divisions.

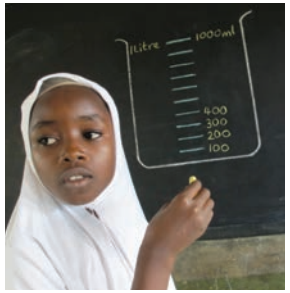

Ask, 'What is this scale counting in?' Choose some pupils to label the divisions.

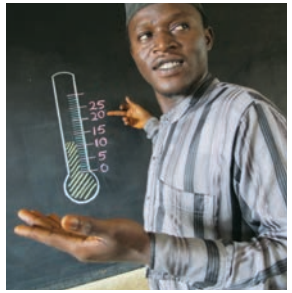

Point to different divisions on the scales and choose some pupils to read them.

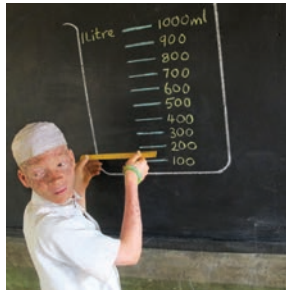

Ask some pupils to point to 16°C, 500g and 200ml on the scales.

15 minutes **How**

15 minutes

25 minutes Word problems

5 minutes

Daily practice

Whole class teaching

Ask the pupils to say what equipment is used to measure weight, temperature, capacity and length.

Remind the pupils that measuring scales use different counting systems.

Ask the pupils to count in fives, twenties and hundreds, from 0 to 200.

Teach How? Reading scales, as shown left.

Introduction

Pair task

Write the following on the chalkboard:
+ − x ÷

Ask the pupils to say as many words as they can for each sign, eg: plus, add, more than, increase, subtract, minus.

Choose some pupils to help you complete the following calculations, using the shortest method for each:
485 + 267 =
385 – 147 =
36 x 5 =
42 ÷ 7 =

Main activity

Group task

Read and explain the following word problems on the chalkboard:

'Asabe has 4 sacks with 48 carrots in each. Adamu has 9 sacks with 24 carrots in each. Who has the most carrots? How many more carrots has he got?'

'Fatima starts work at 09:25. She works for 3 hours and 30 minutes. When does she leave work?'

'The teacher shares 480 pencils equally between 2 classes. There are 24 pupils in each class. How many pencils does each pupil get?'

Ask the groups to say the calculations needed for each problem.

Explain that they may need more than one calculation, eg: for the first one they need to do two multiplications (48 x 4 and 24 x 9) and then subtract the answers.

Ask the groups to complete the calculations in their exercise books.

Choose some pupils to explain their calculations on the chalkboard.

Plenary

Whole class teaching

Praise the pupils for all the mathematics they have learned this year.

Ask the pupils to say what they have enjoyed learning about and any aspects they have found difficult.

Credits

Many different stakeholders have contributed to the development and production of these lesson plans.

Much of the work was done by the Kwara State School Improvement Team.

Special thanks go to

Honourable Commissioner of Education and Human Capital Development (MOEHCD), Alhaji Mohammed Atolagbe Raji, the Executive Chairman of the State Universal Basic Education Board (SUBEB), Alhaji (Barr) Lanre Daibu and their staff for their time and valuable input.

The Teacher Development Division School, MOEHCD, School Improvement Unit, SUBEB and the State School Improvement Team (SSIT) for their contributions.

Thanks also go to all the teachers who have used these plans and started to bring about change in their classrooms.

This document is issued for the party which commissioned it and for specific purposes connected with the captioned project only. It should not be relied upon by any other party or used for any other purpose.

We accept no responsibility for the consequences of this document being relied upon by any other party, or being used for any other purpose, or containing any error or omission which is due to an error or omission in data supplied to us by other parties.

These materials were produced with UKaid technical assistance from DFID under ESSPIN.

Copyright © Cambridge Education Limited 2016.

jigawa-5-num-weeks-26-30-closeout.indd 67 11/10/16 1:10 PM

This publication is not for sale

These numeracy lesson plans belong to:

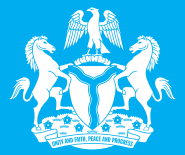

Jigawa State Government

Produced with the support of

esspin
Education Sector Support Programme in Nigeria

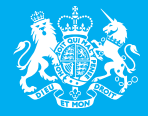

UKaid
from the Department for International Development

jigawa-5-num-weeks-26-30-closeout.indd 68 11/10/16 1:10 PM